数学

亮眼睛·学习丛书

提高版

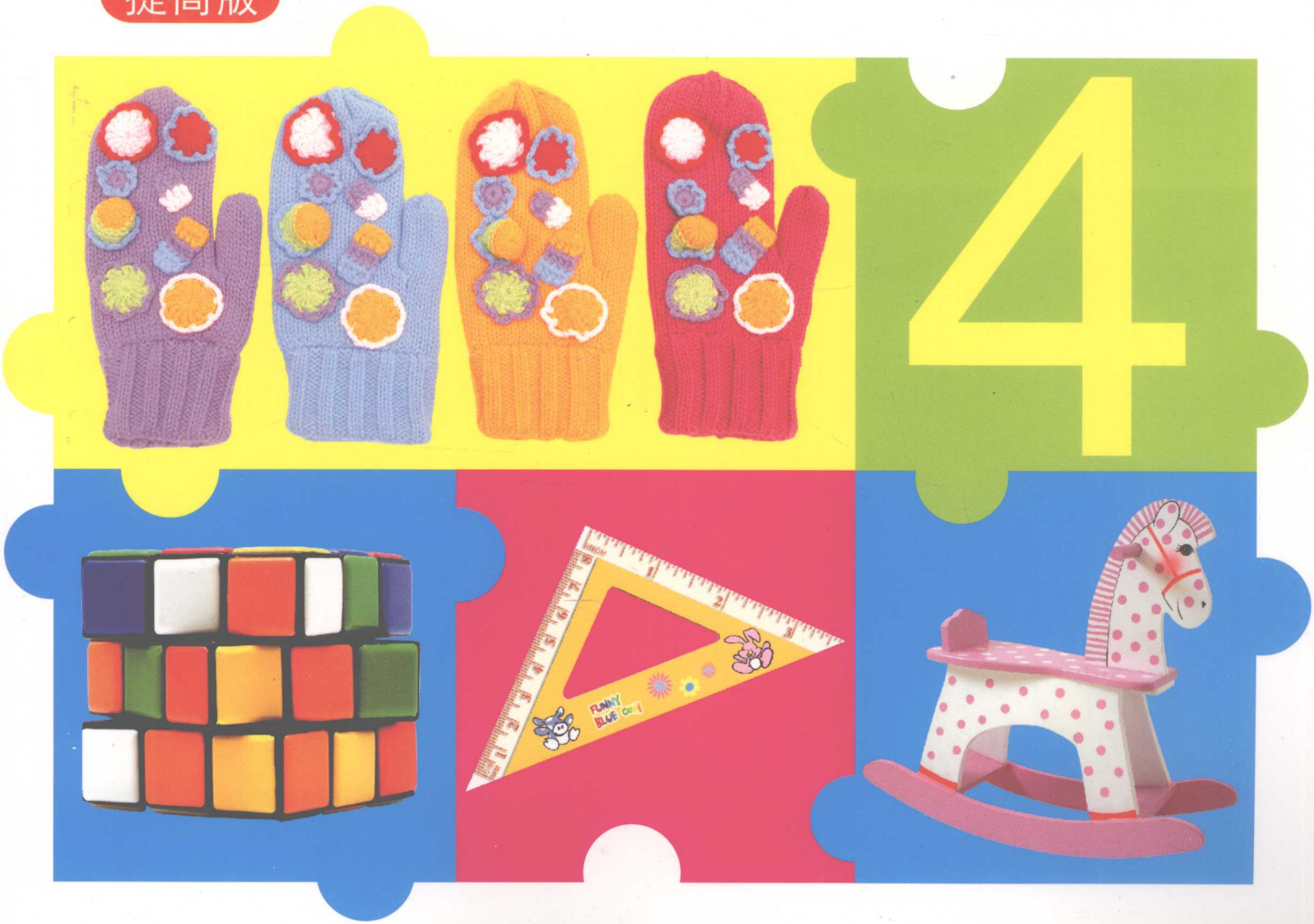

北方妇女儿童出版社

数学

提高版

亮眼睛·学习丛书

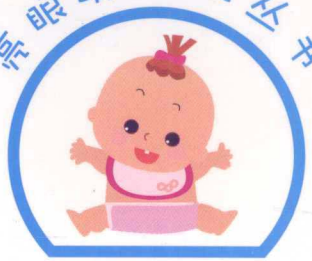

北方妇女儿童出版社

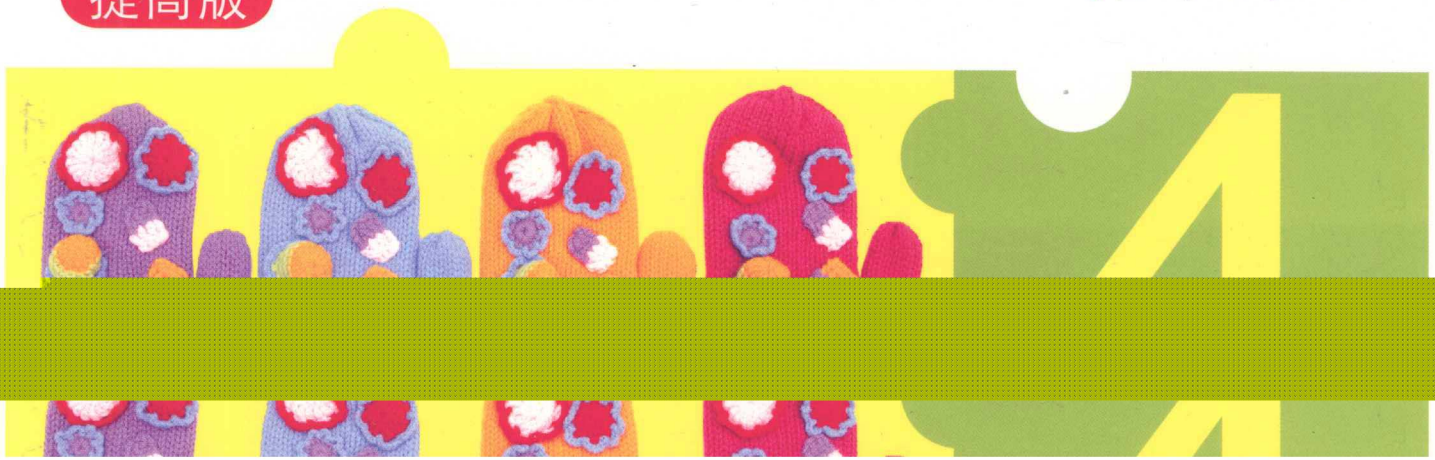

数学

one 1

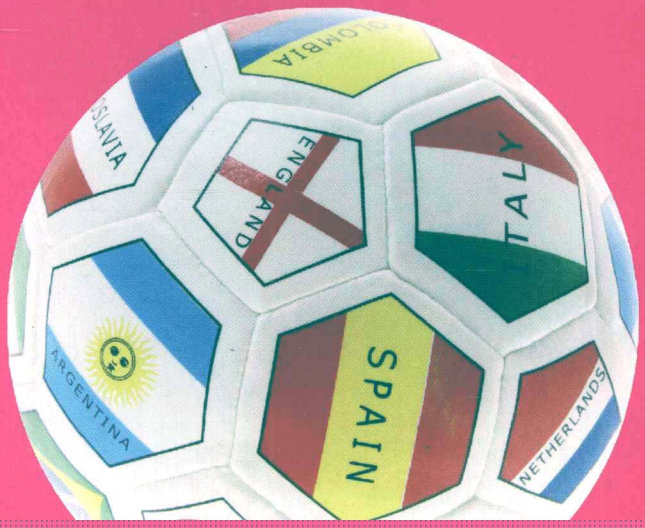

此为试读，需要完整PDF请访问：www.ertongbook.com

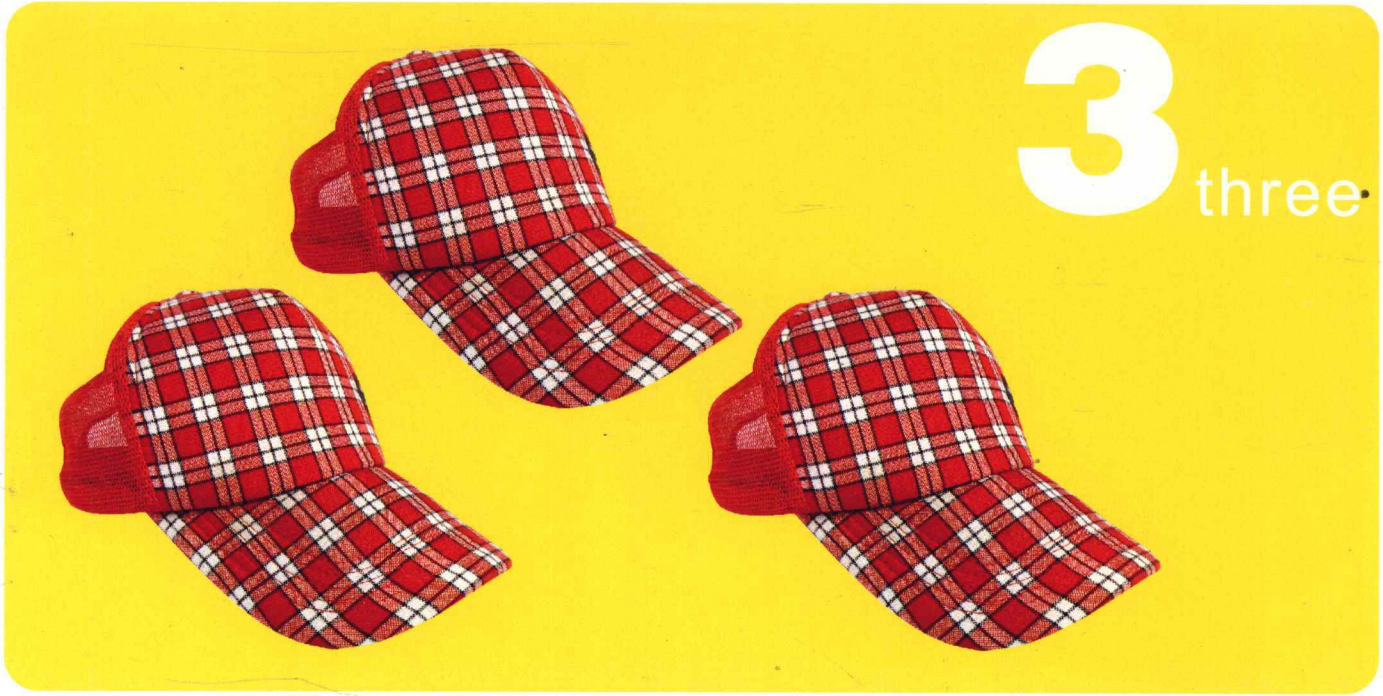
3

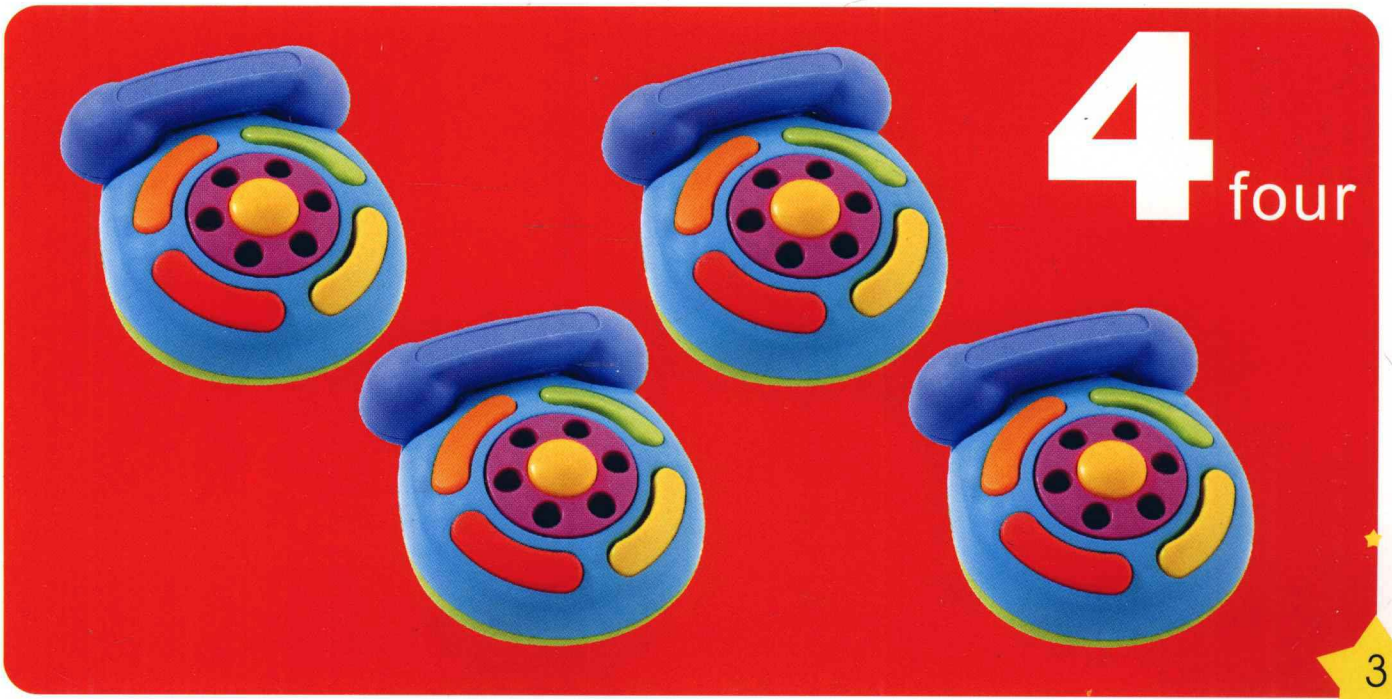

three

4

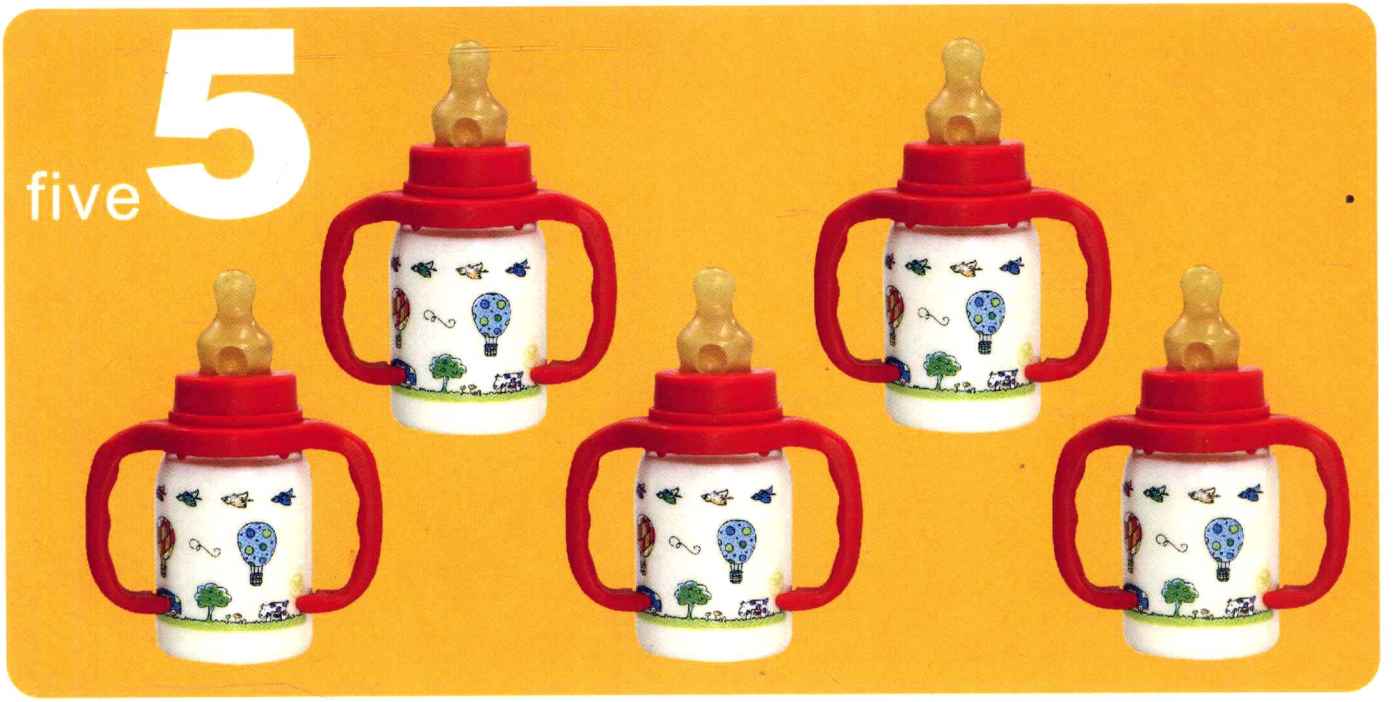

four

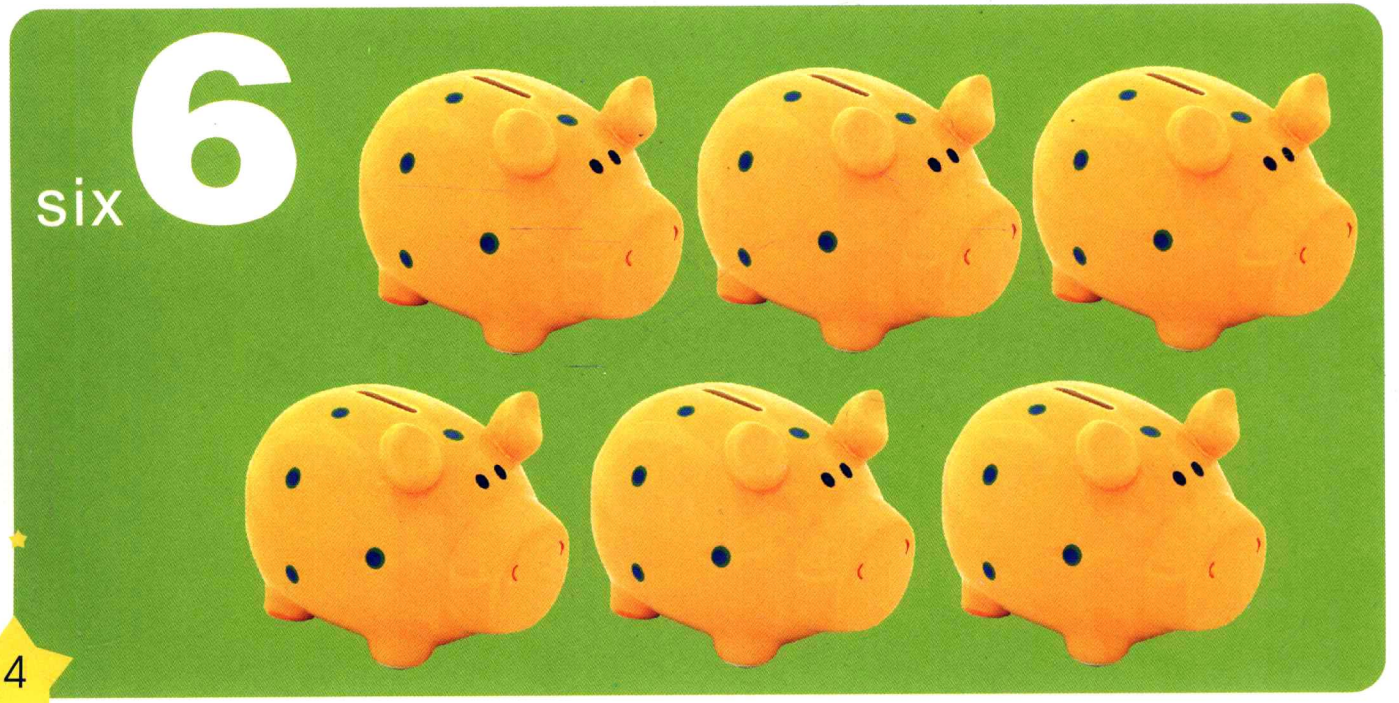

five
5

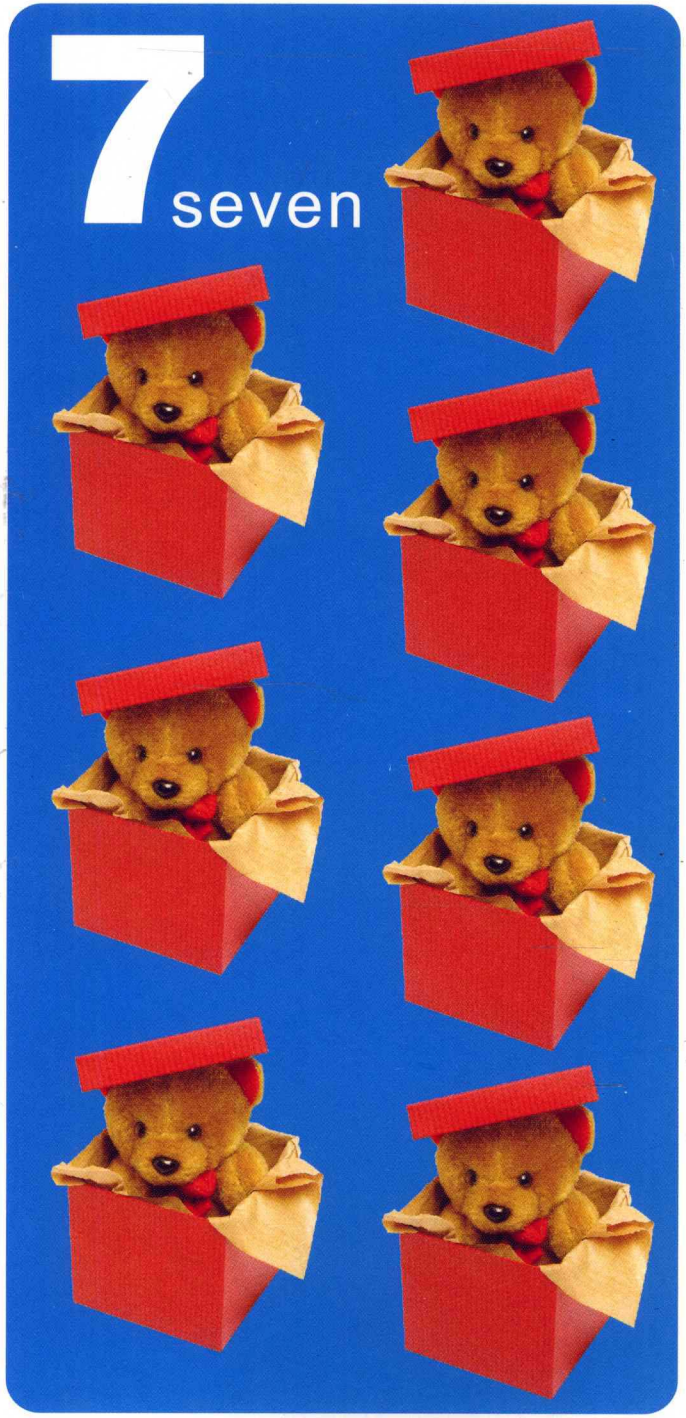

six
6

7

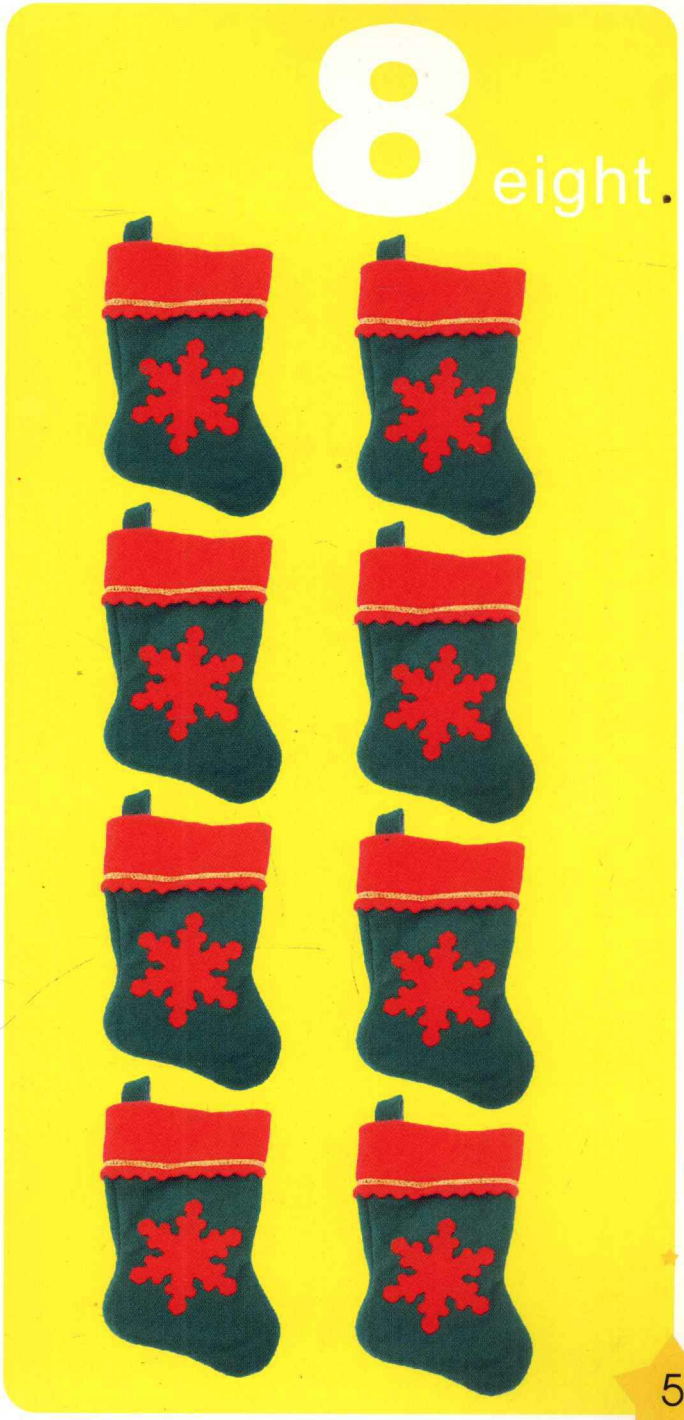

seven

8
eight.

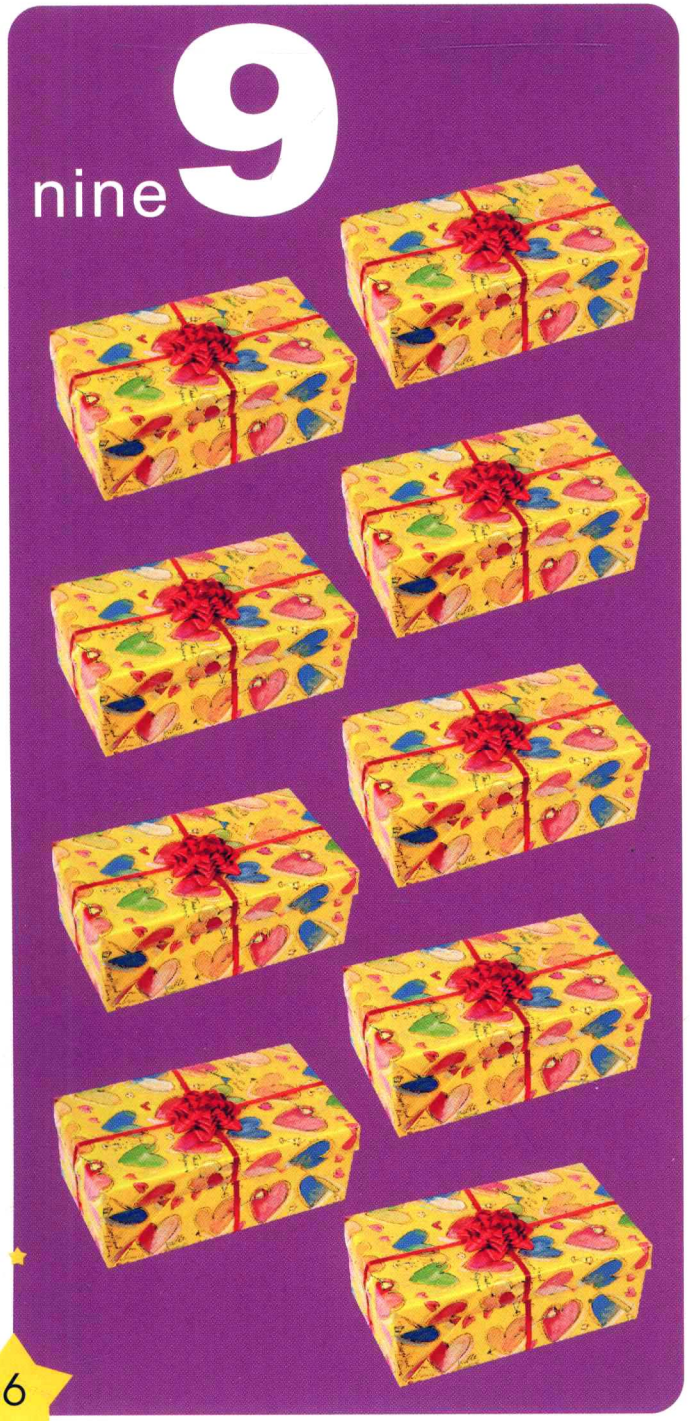
nine 9

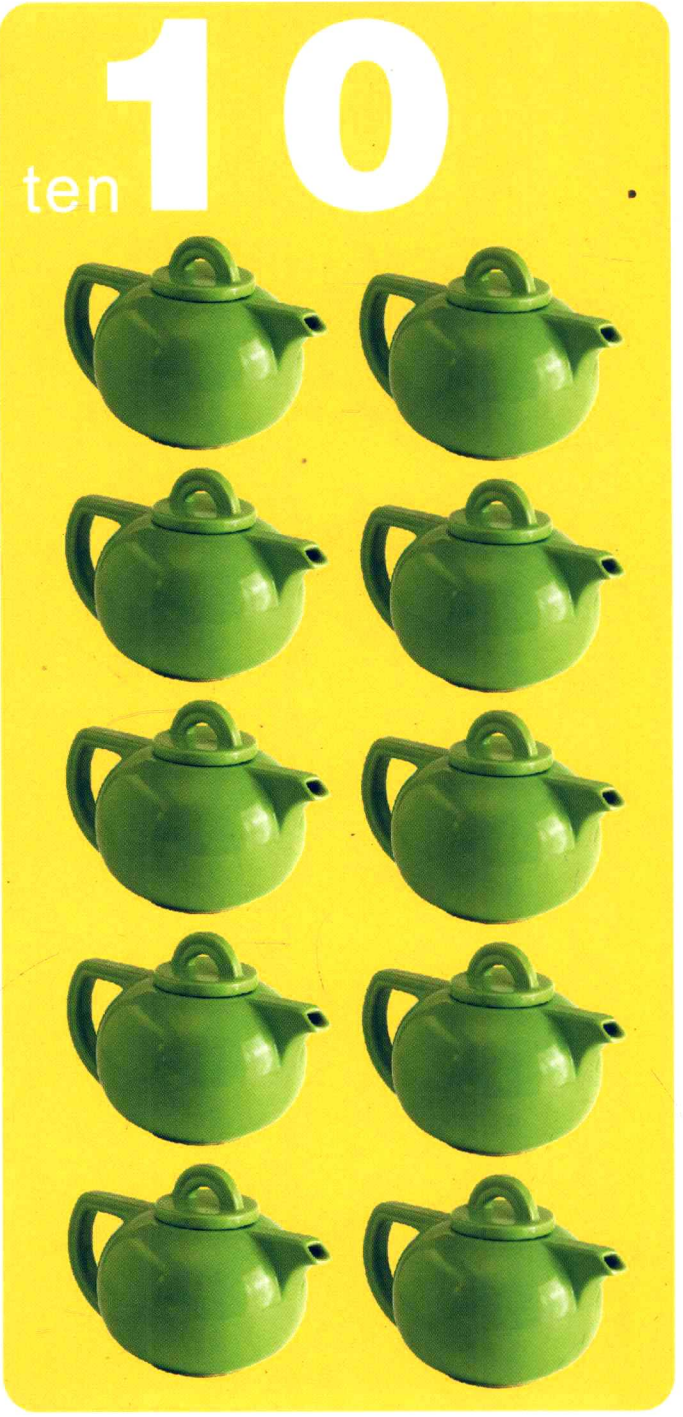
ten 10

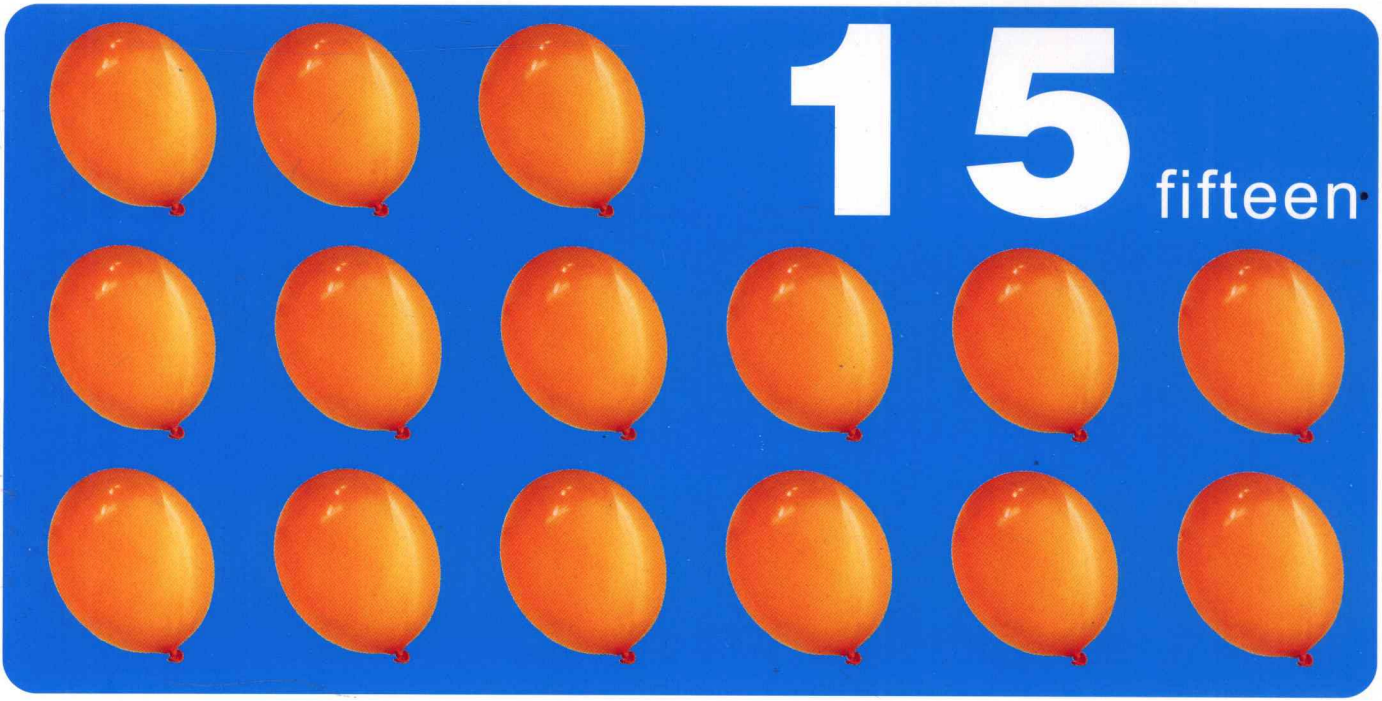

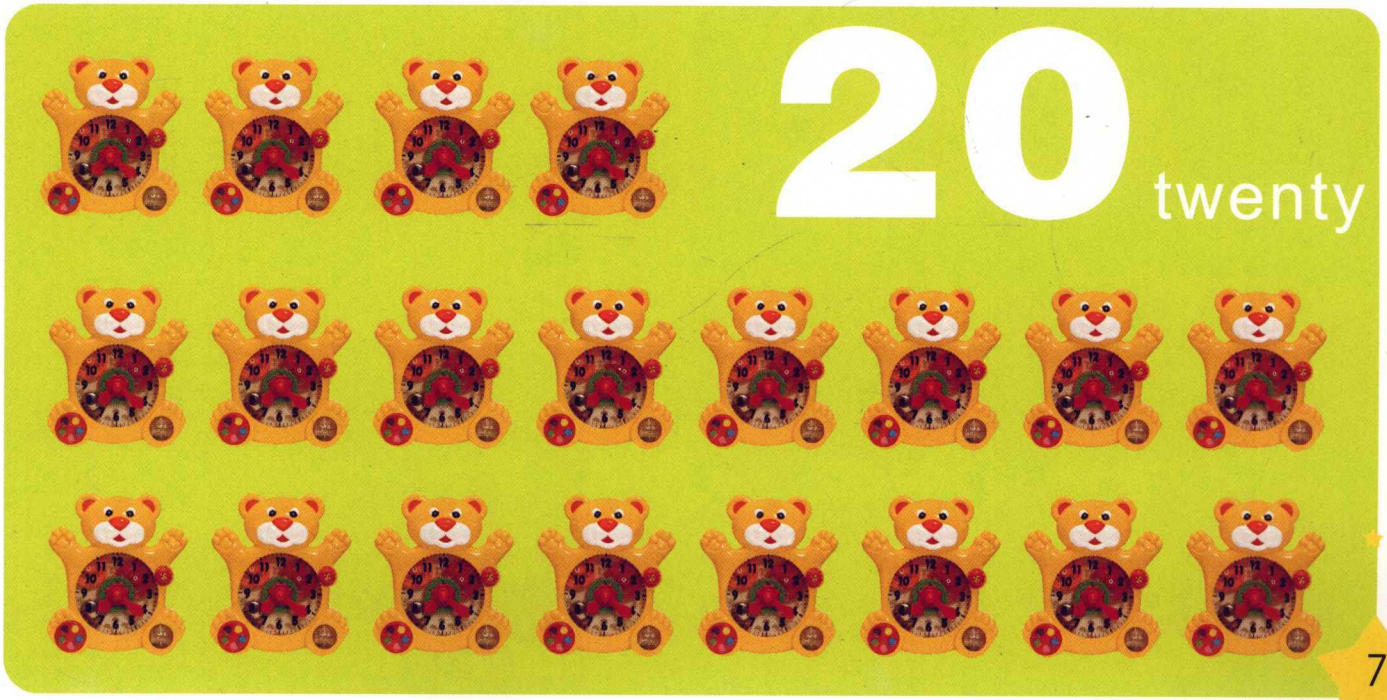

15
fifteen

20
twenty

thirty **30**

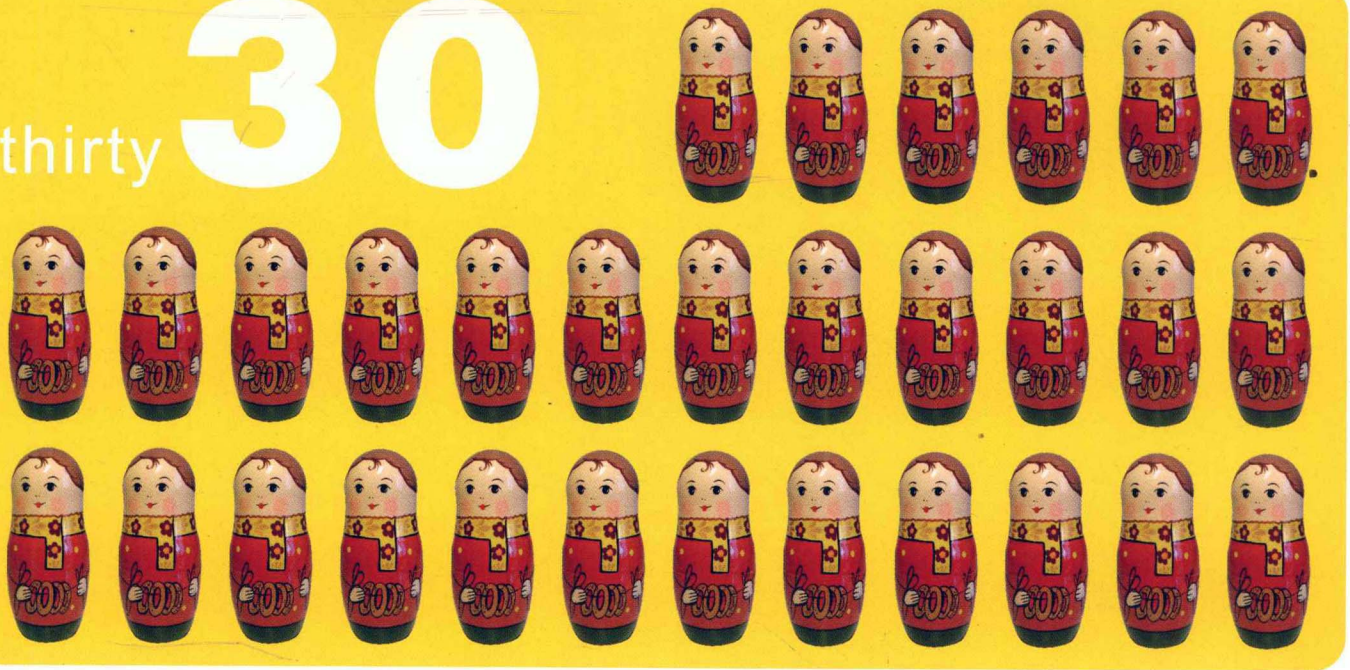

forty **40**

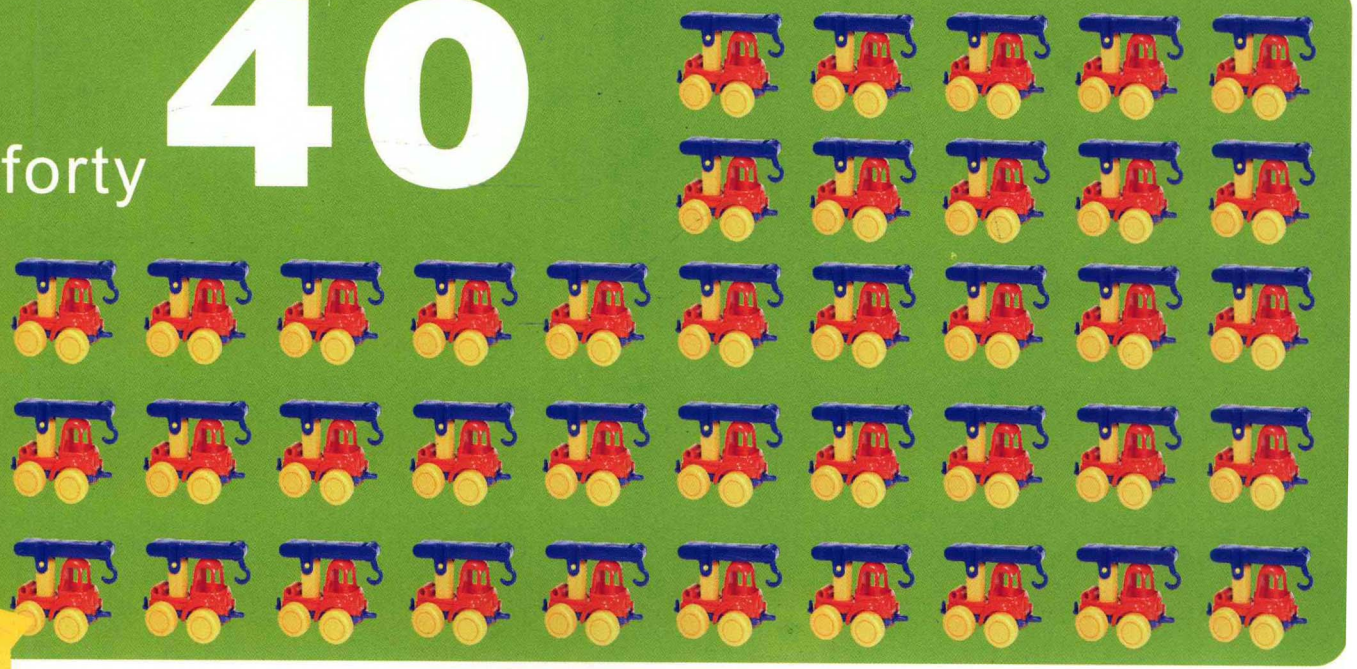

50 fifty.

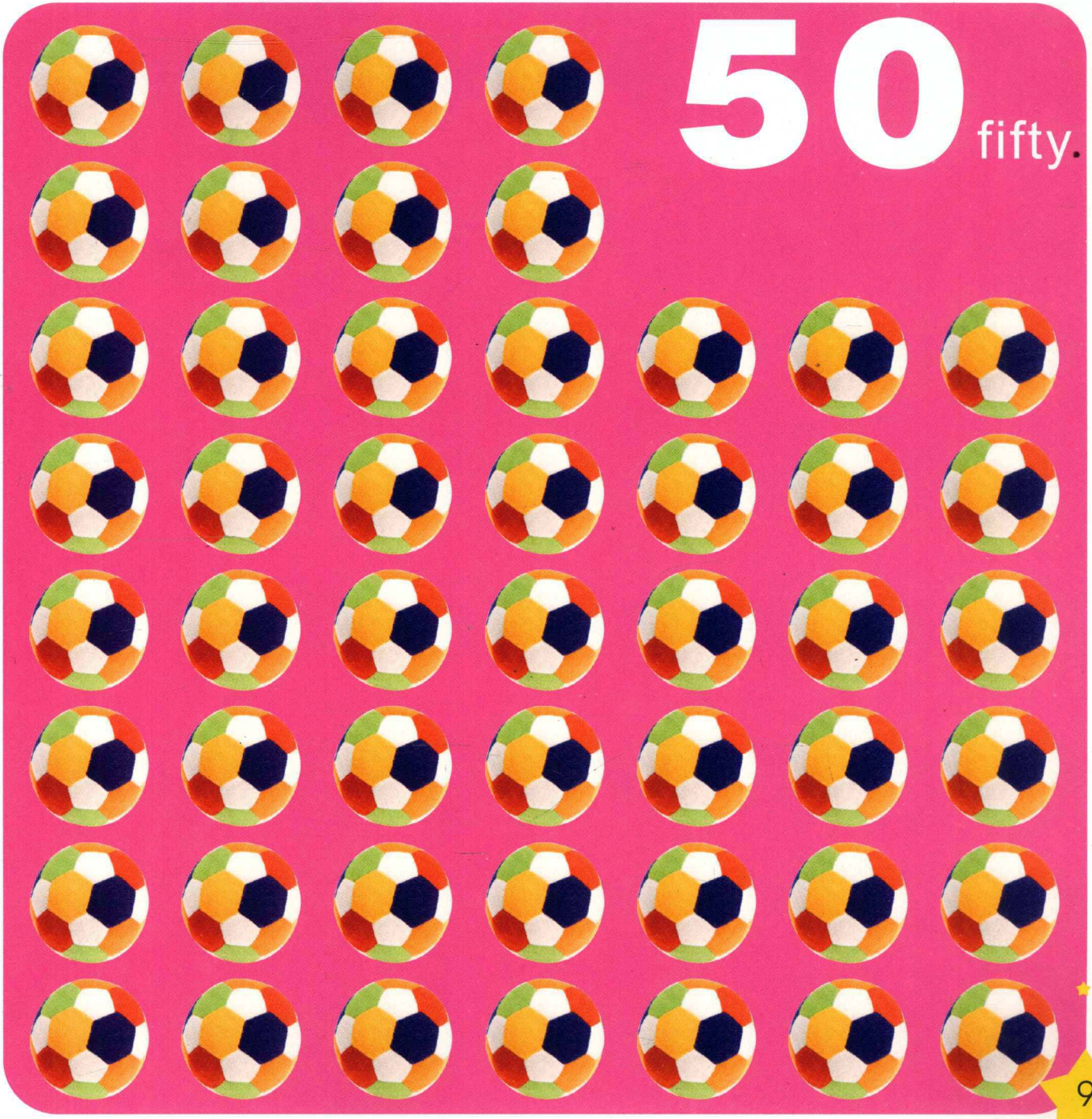

此为试读，需要完整PDF请访问：www.ertongbook.com

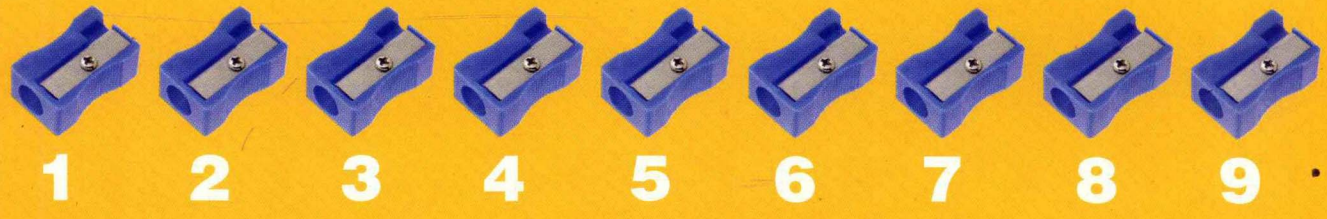

1 2 3 4 5 6 7 8 9

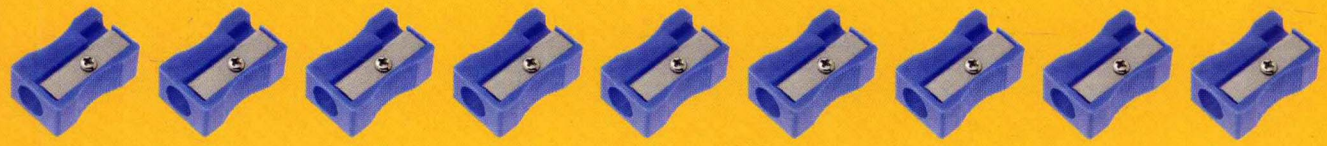

19 20 21 22 23 24 25 26 27

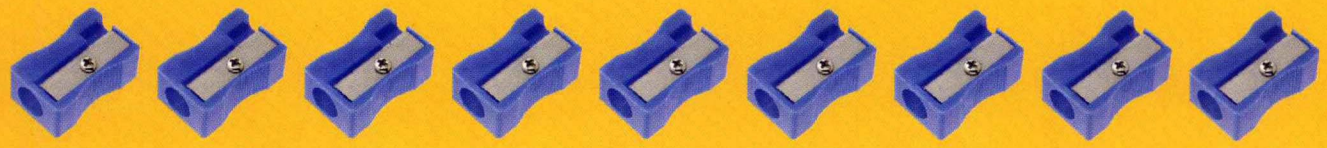

37 38 39 40 41 42 43 44 45

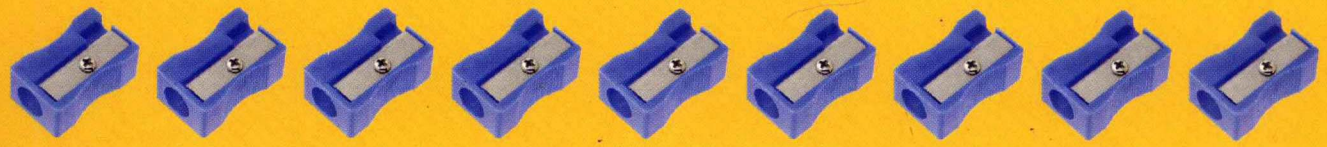

55 56 57 58 59 60 61 62 63

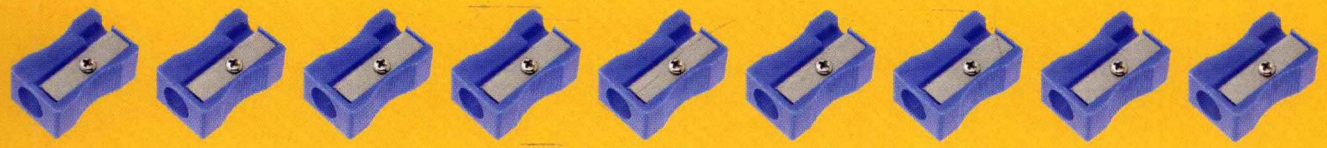

73 74 75 76 77 78 79 80 81

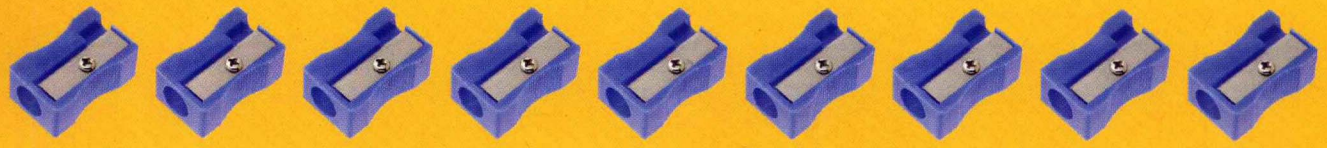

91 92 93 94 95 96 97 98 99

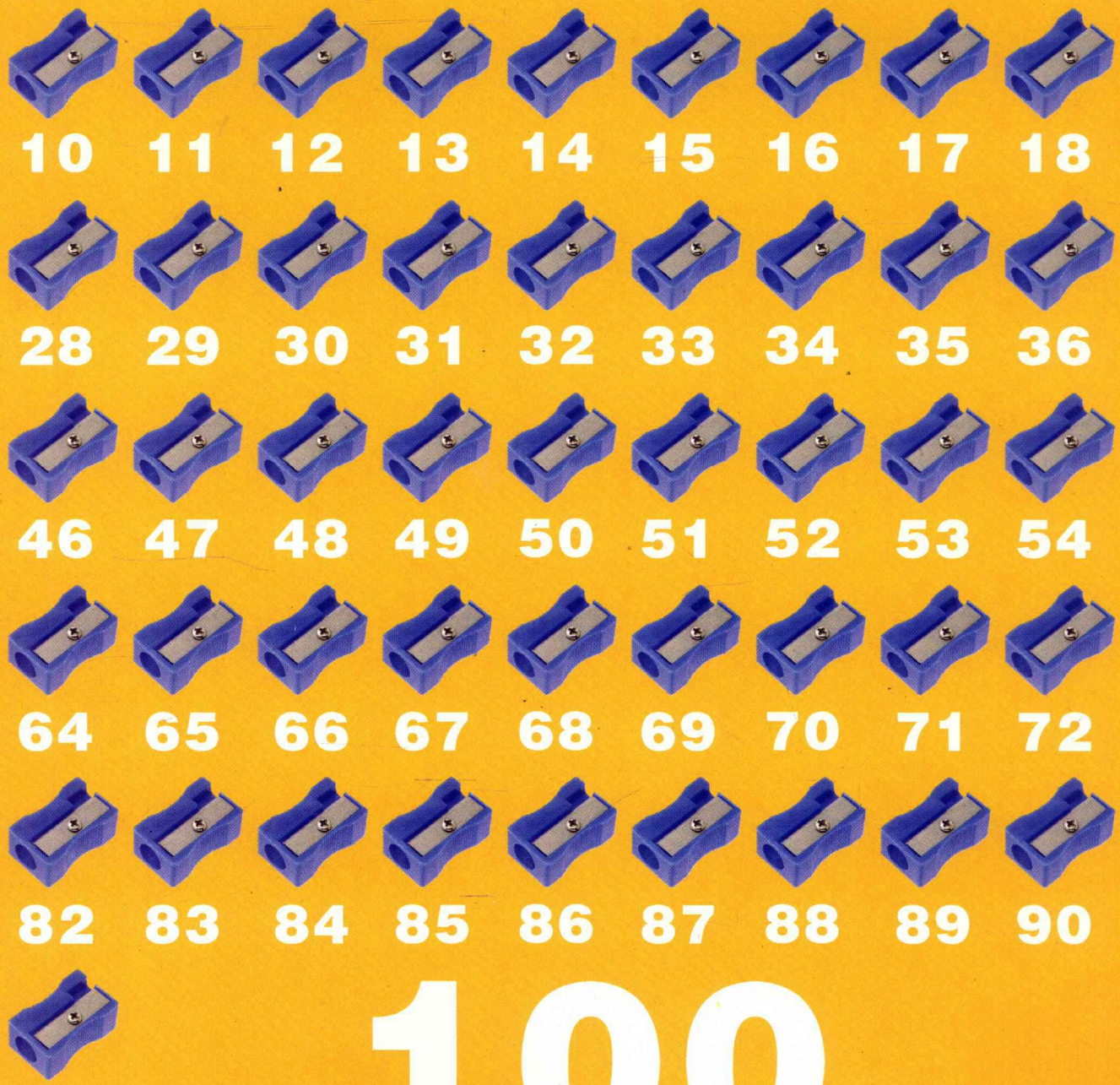
10 11 12 13 14 15 16 17 18
28 29 30 31 32 33 34 35 36
46 47 48 49 50 51 52 53 54
64 65 66 67 68 69 70 71 72
82 83 84 85 86 87 88 89 90
100

100 hundred

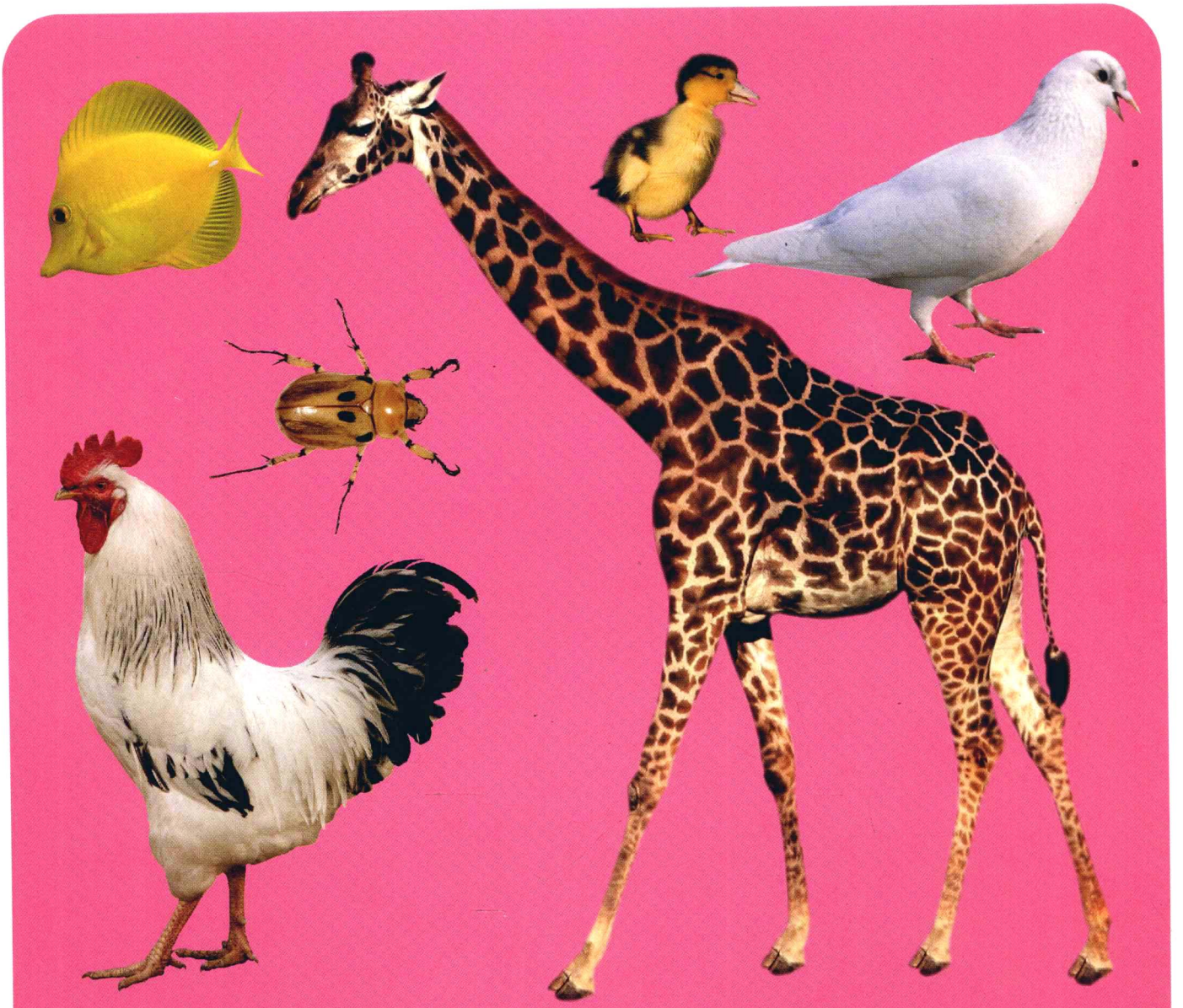

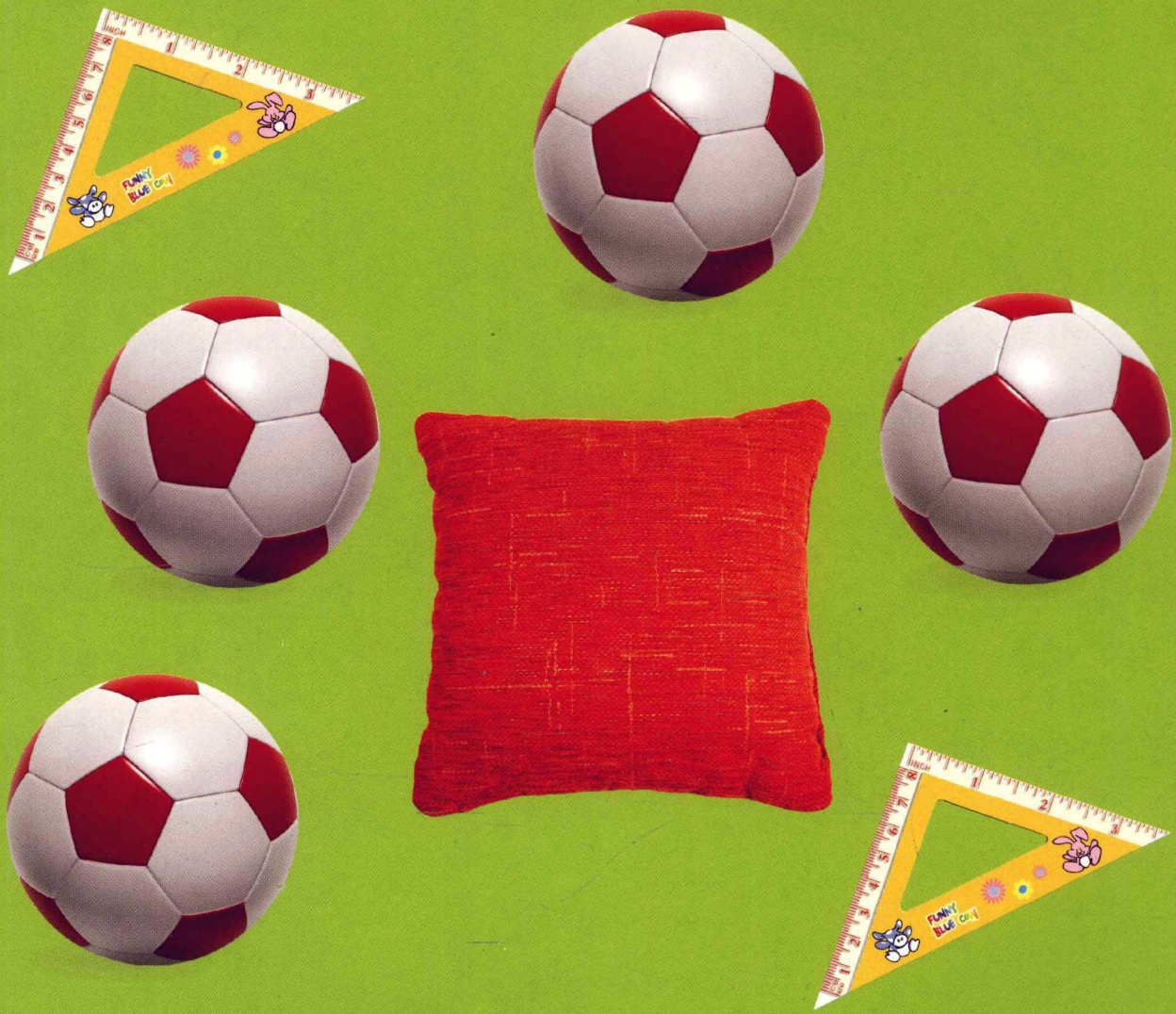

图中几只动物有2条腿？几只动物有4条腿？几只动物有6条腿？几只动物没有腿？

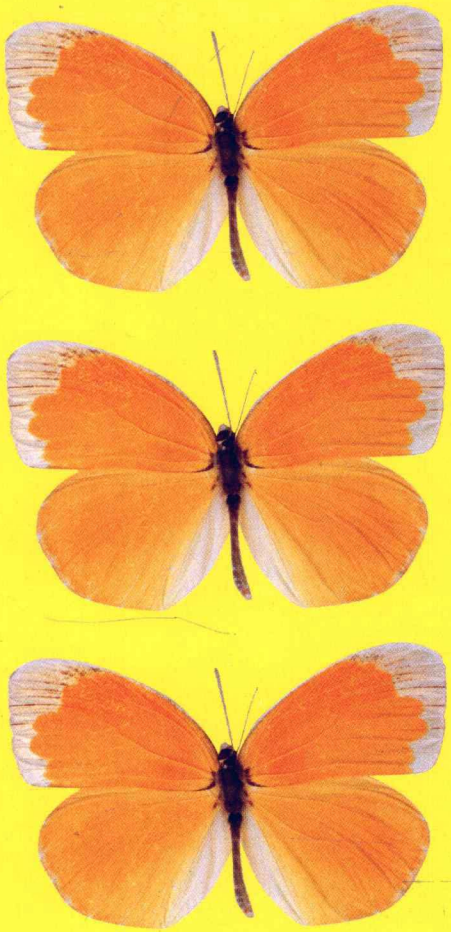

图中有几个三角形？几个方形？几个圆形？

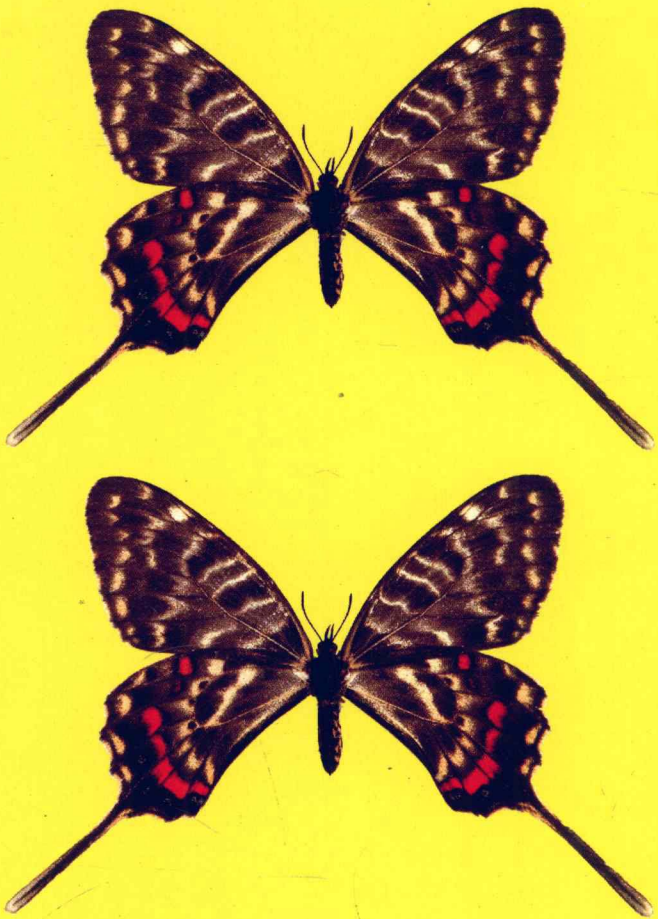

3+2=5

图中有几只黄蝴蝶？几只花蝴蝶？一共有几只蝴蝶？

数学子

数学

此为试读，需要完整PDF请访问：www.ertongbook.com