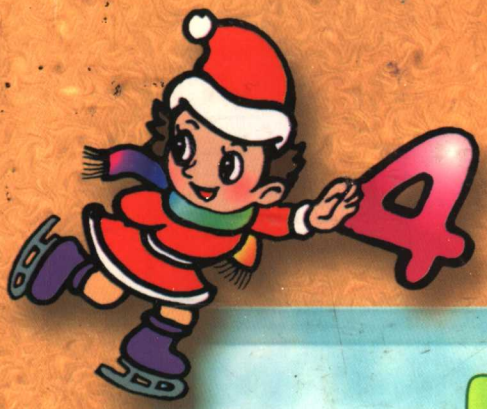

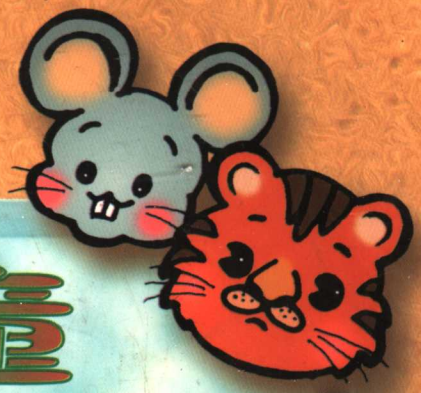

儿童启蒙数学

②

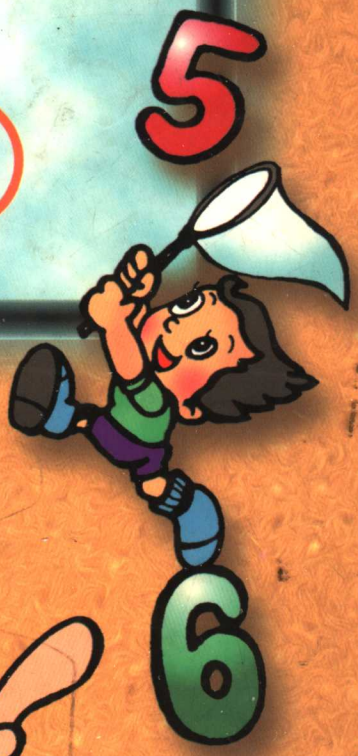

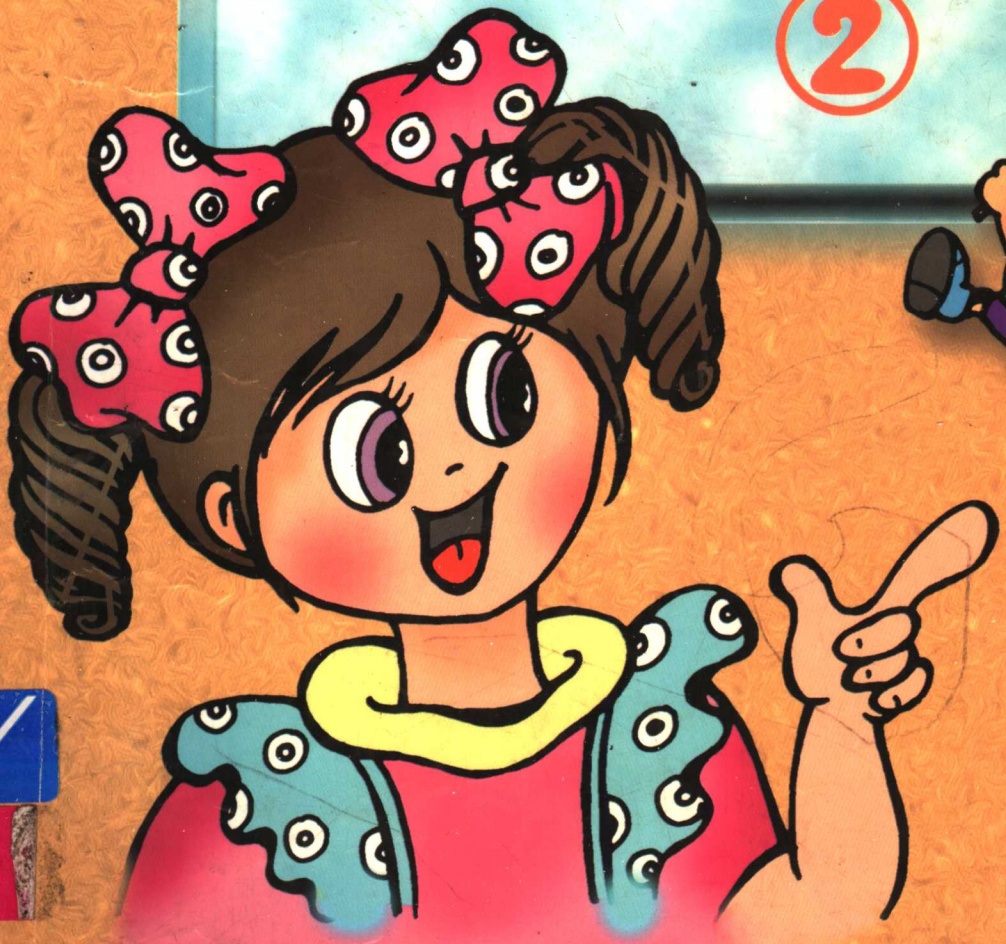

科学普及出版社

儿童启蒙数学

②

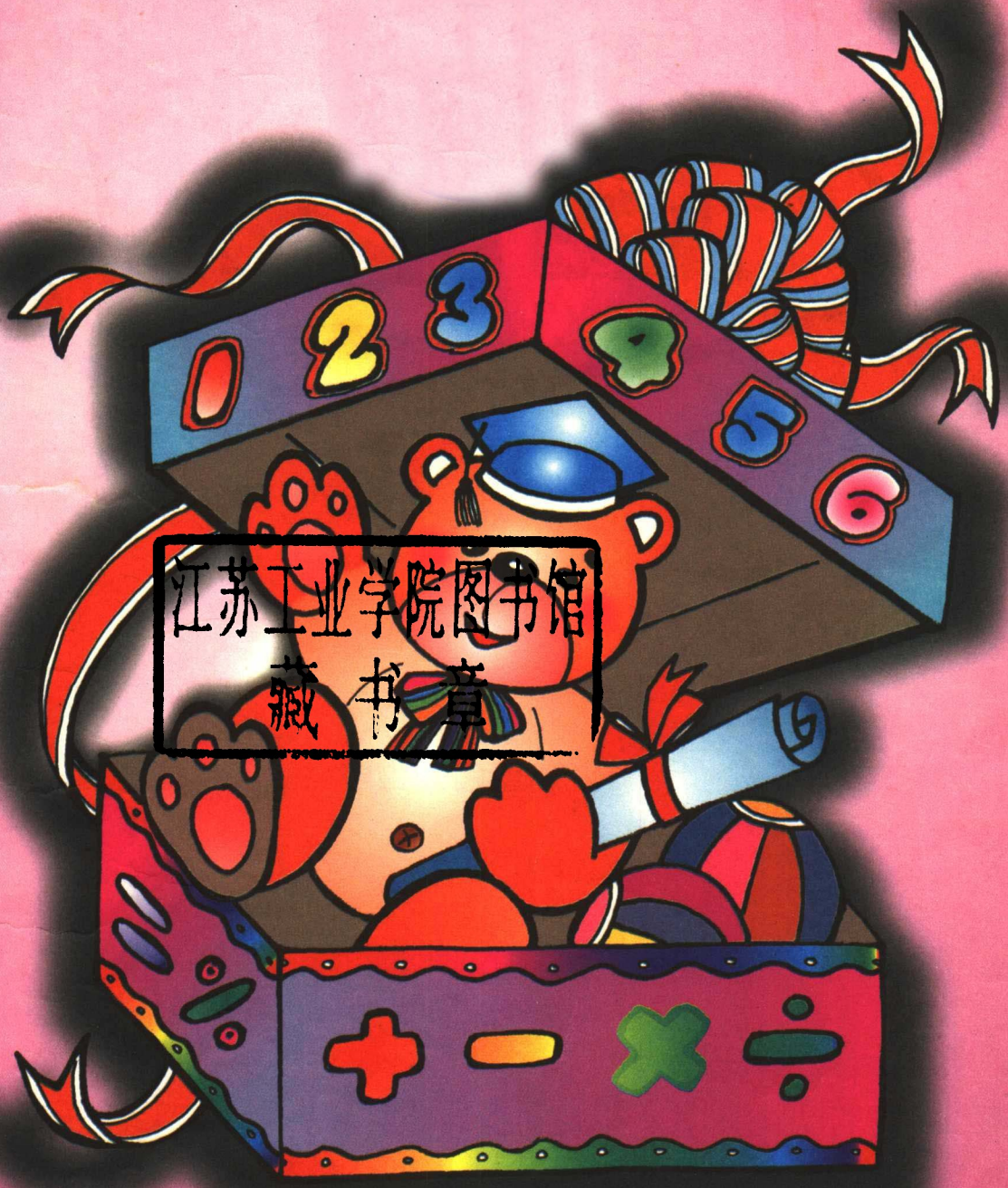

江苏工业学院图书馆
藏书章

科学普及出版社
·北京·

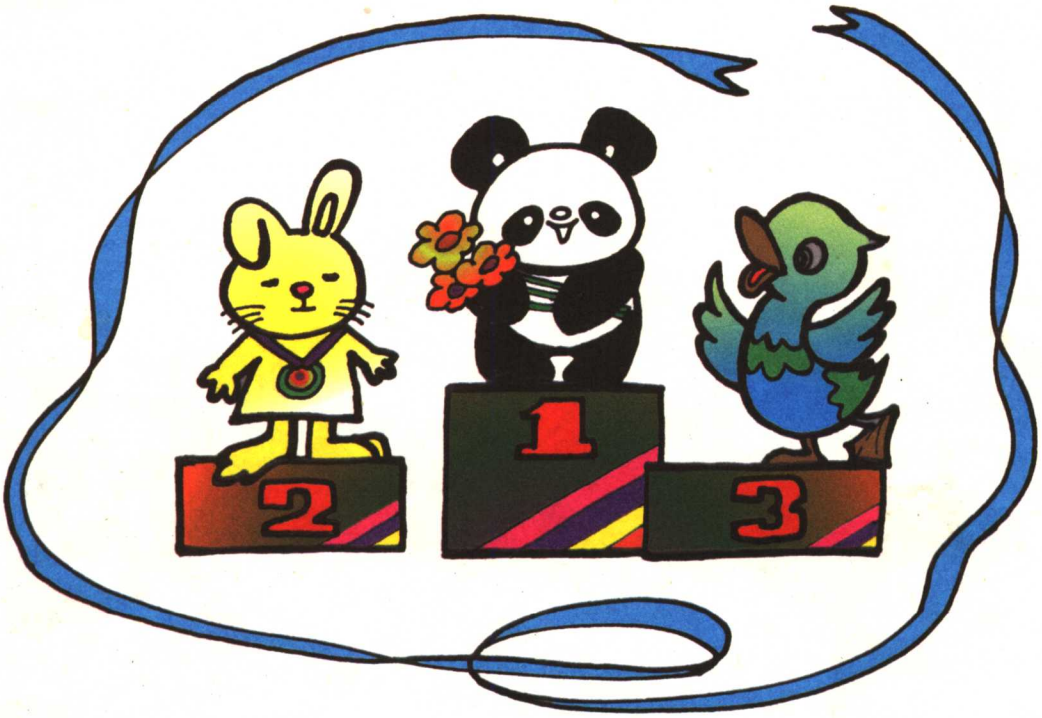

儿童启蒙数学

②

科学普及出版社出版
北京海淀区白石桥路32号　　邮政编码：100081
新华书店北京发行所发行　　各地新华书店经售
北京尖端彩色印刷有限公司印刷

*

开本：787毫米×1092毫米　1/16　印张：6.5　字数：146千字
1998年4月第1版　1998年4月第1次印刷
印数：1－10000册　定价：19.00元
ISBN7-110-03335-X/G·1494

数一数

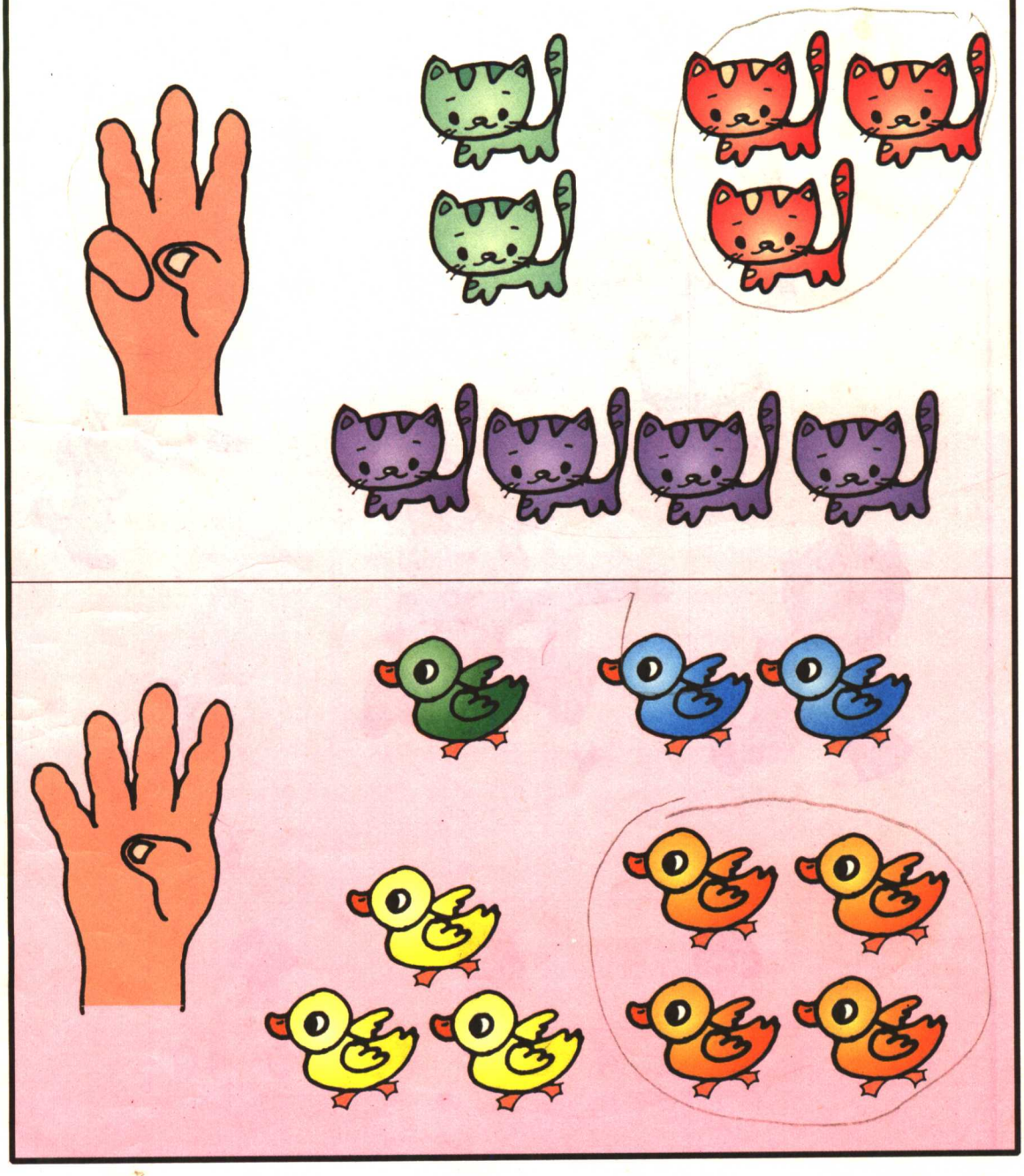

与手指数目相同的小猫是哪一组？与手指数目相同的小鸭是哪一组？找出来用笔圈起来。

数一数

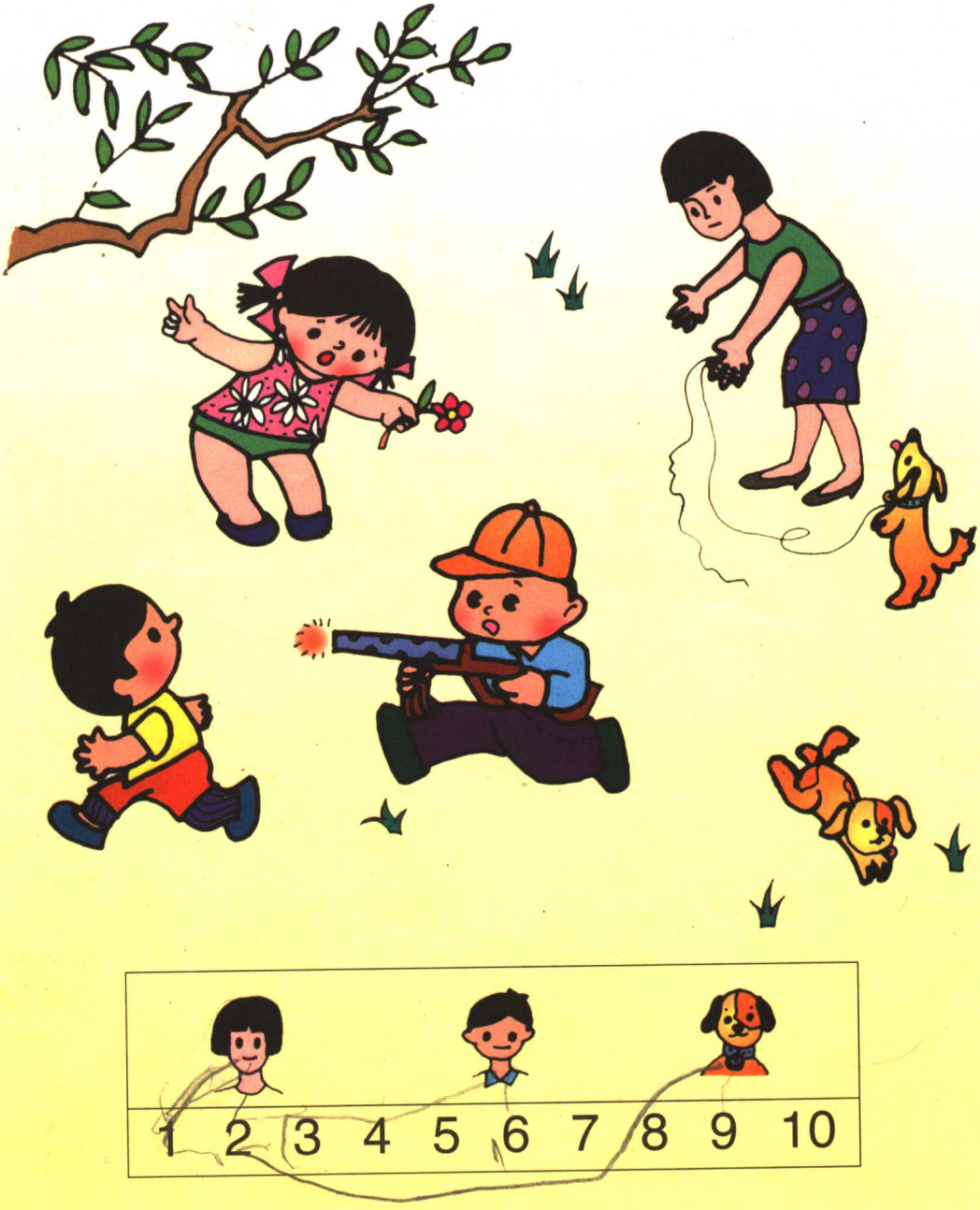

下图中有几只小狗、几位阿姨、几个小朋友？与相应的数字连起来。

试读结束：需要全本请在线购买： www.ertongbook.com

数一数

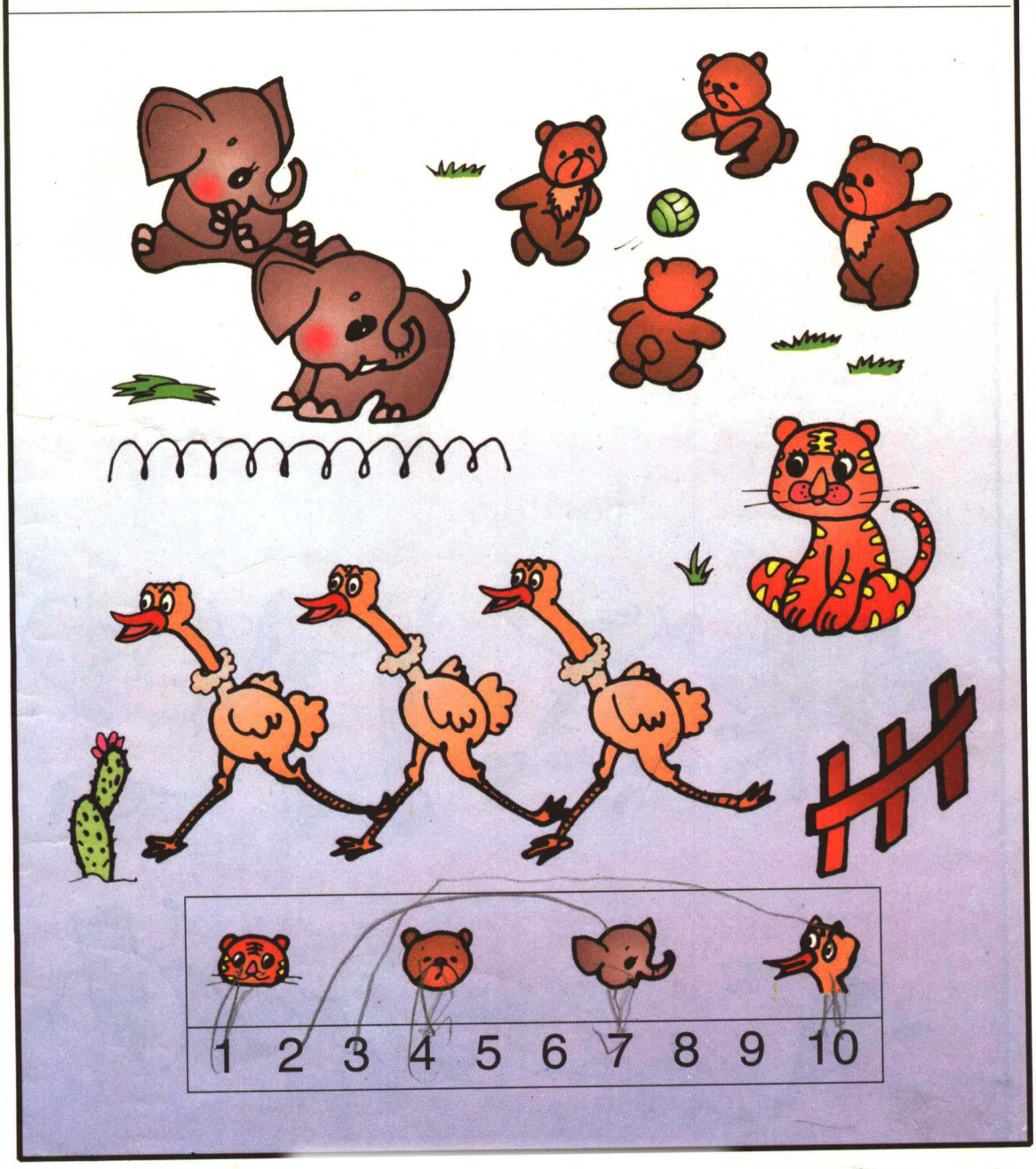

动物园里的动物真多，数一数，老虎、小熊、大象和鸵鸟各有多少只?与相应的数字用线连起来。

连线

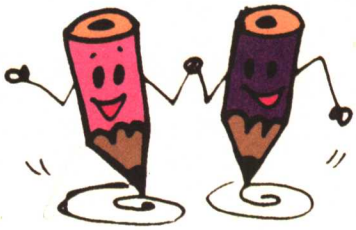

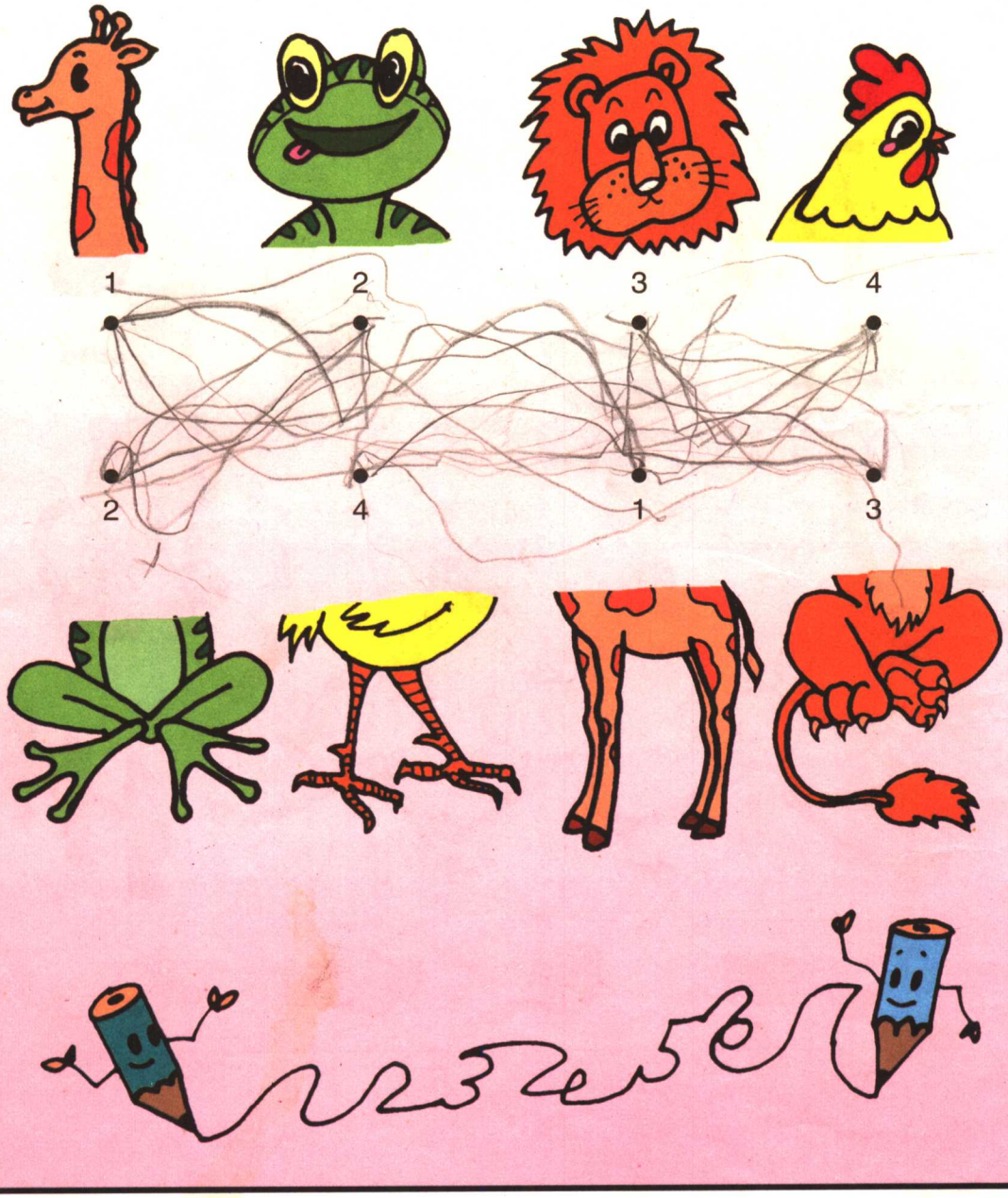

将1与1、2与2、3与3、4与4用线连接起来，看看是什么动物?

找相似

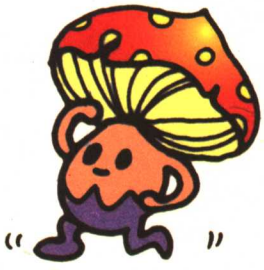

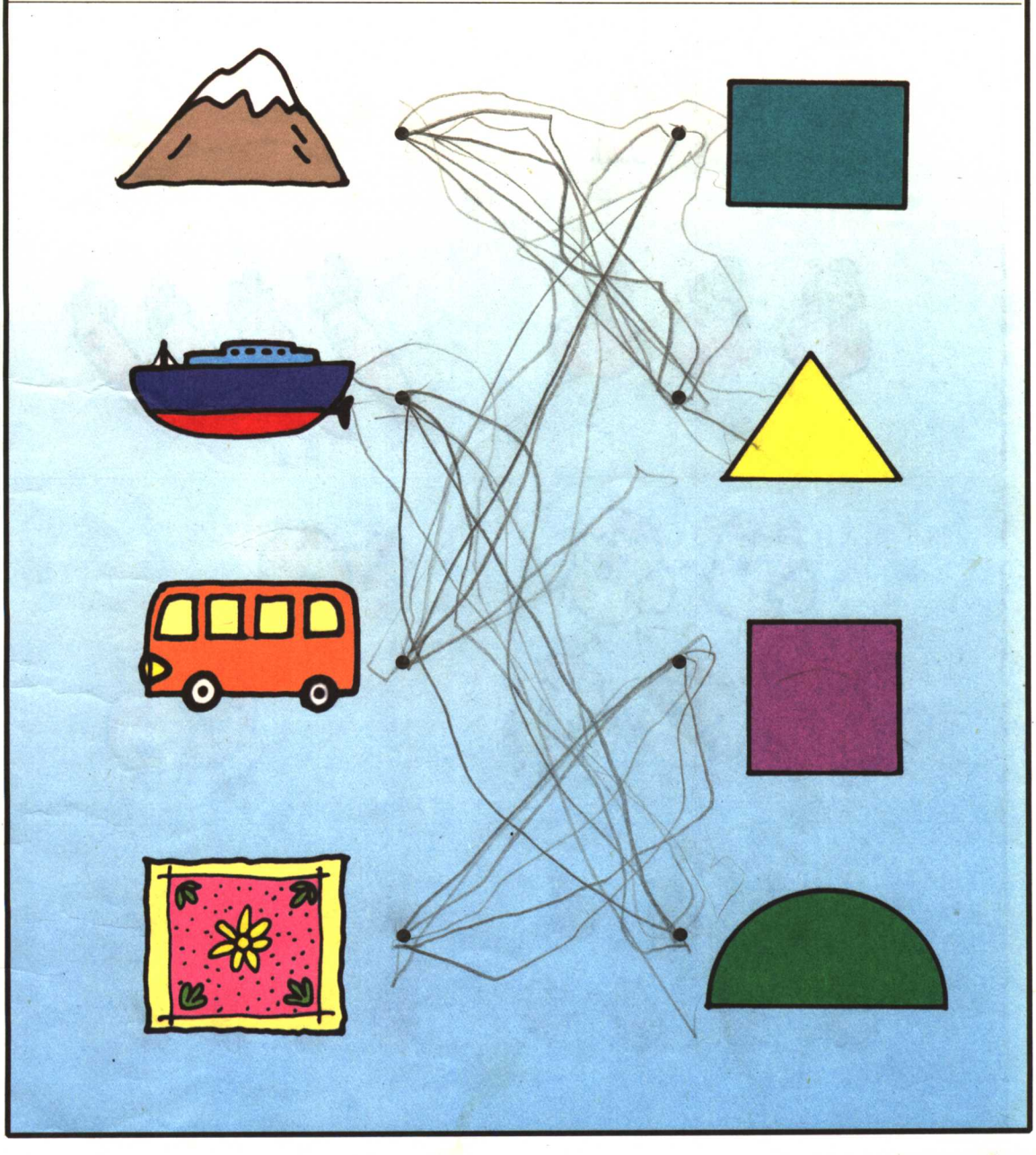

从右边的图形中，找出与小山、轮船、汽车、手帕相似的图形，并用线连起来。

比多少

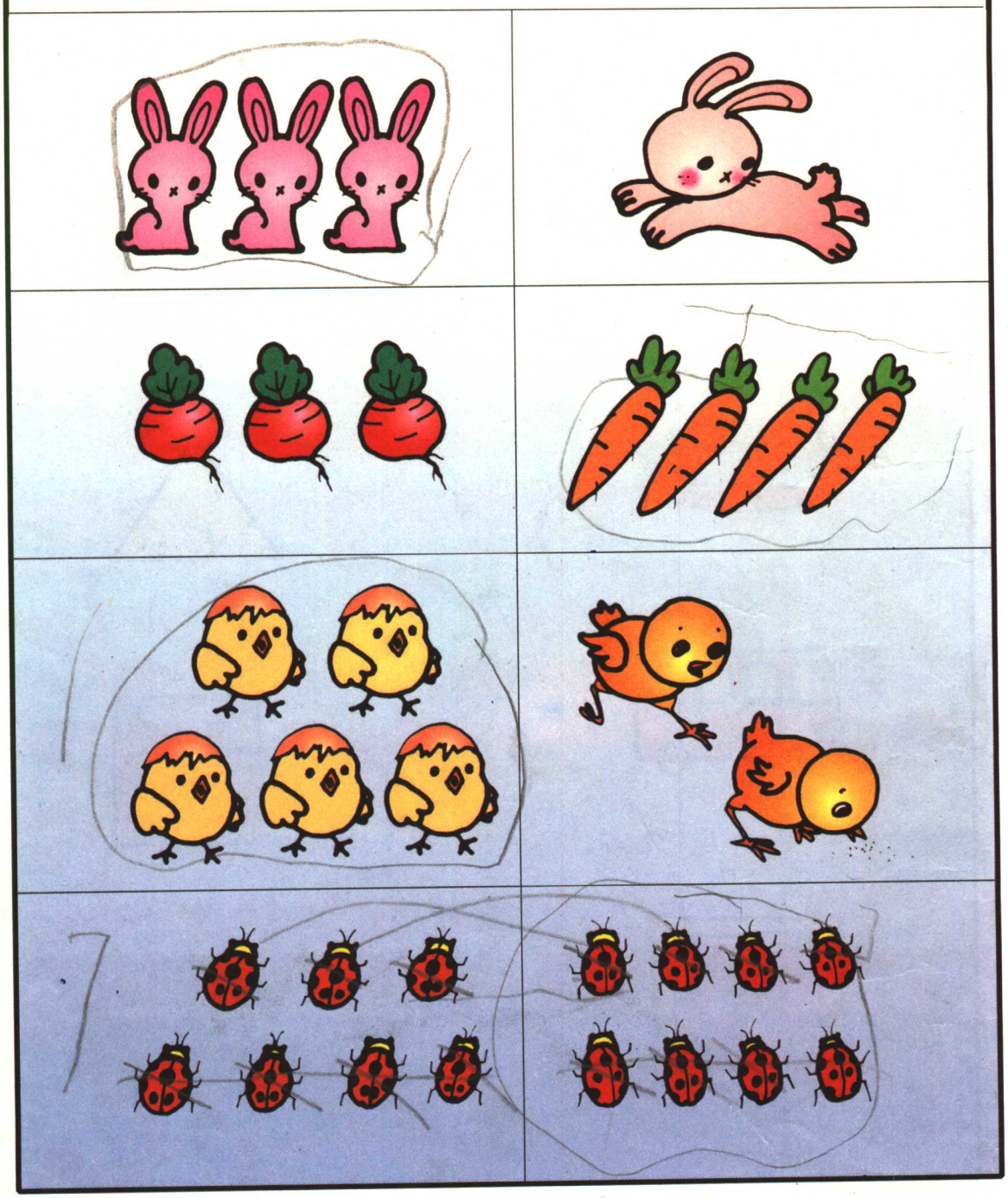

将下图中数目多的那一组圈起来。

数一数

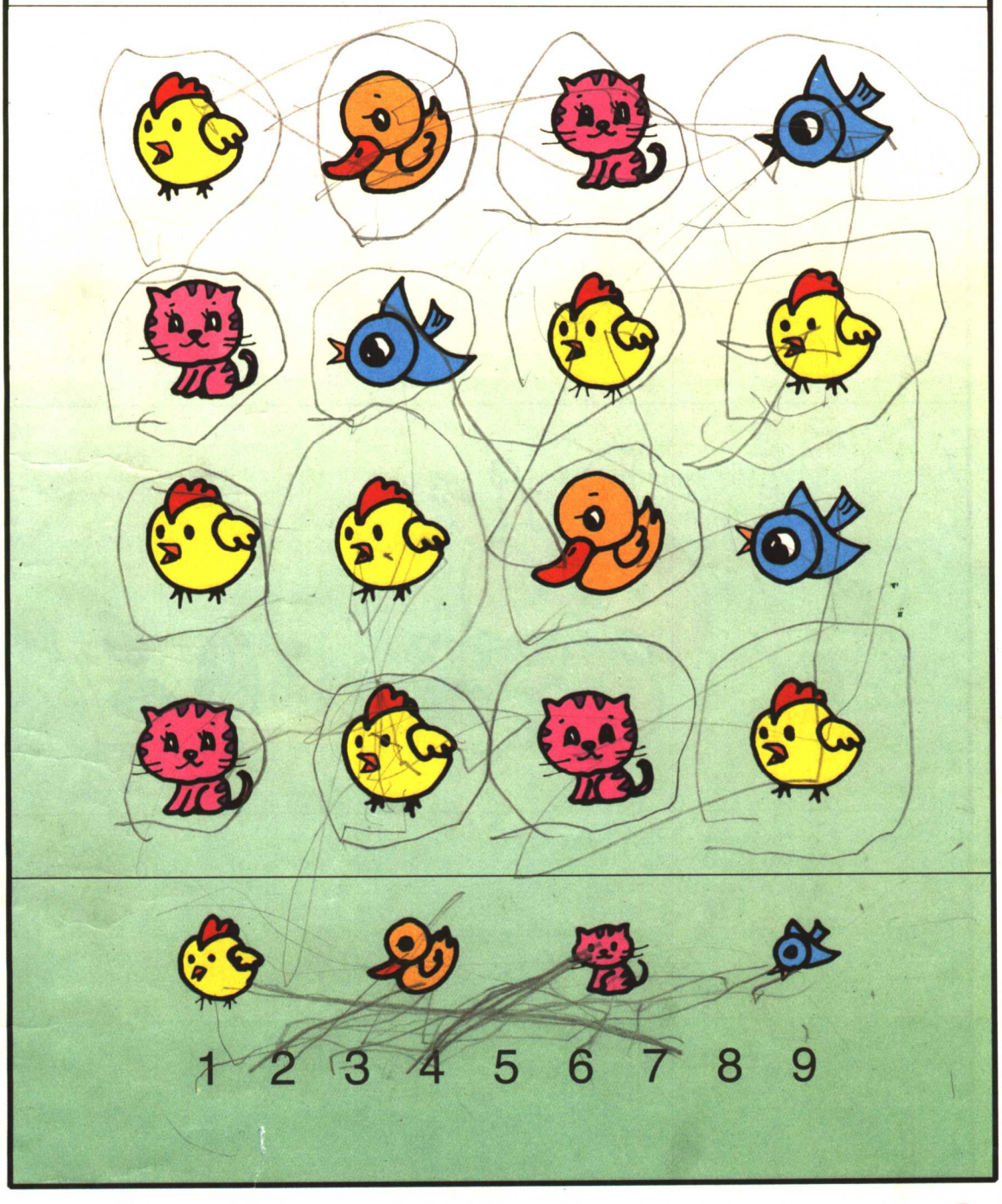

下图中各有多少只小鸡、小鸭、小猫和小鸟？与相应的数字连起来。

数一数

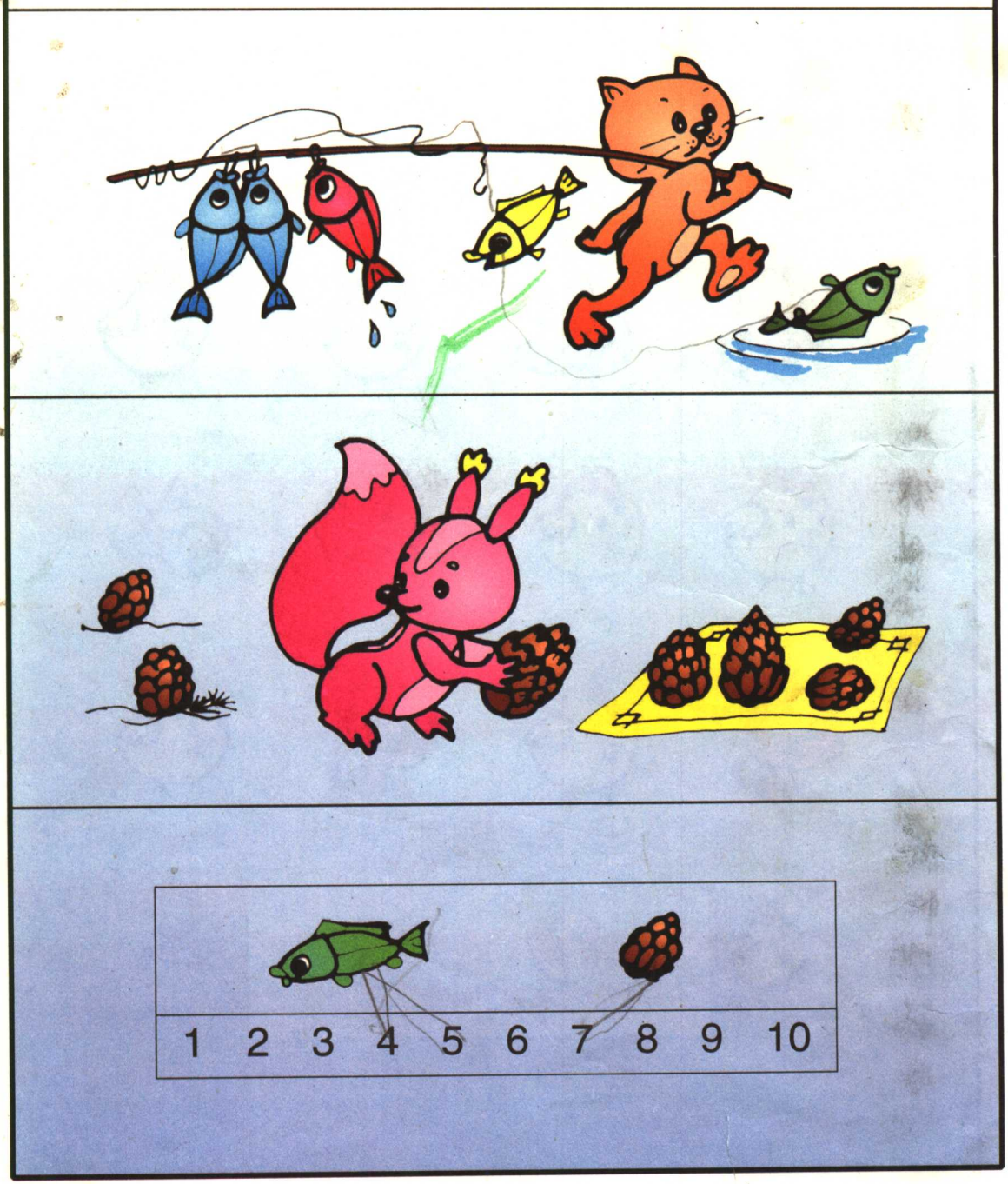

下图中共有多少条鱼，多少个松果？与相应的数字连起来。

试读结束：需要全本请在线购买： www.ertongbook.com

数一数

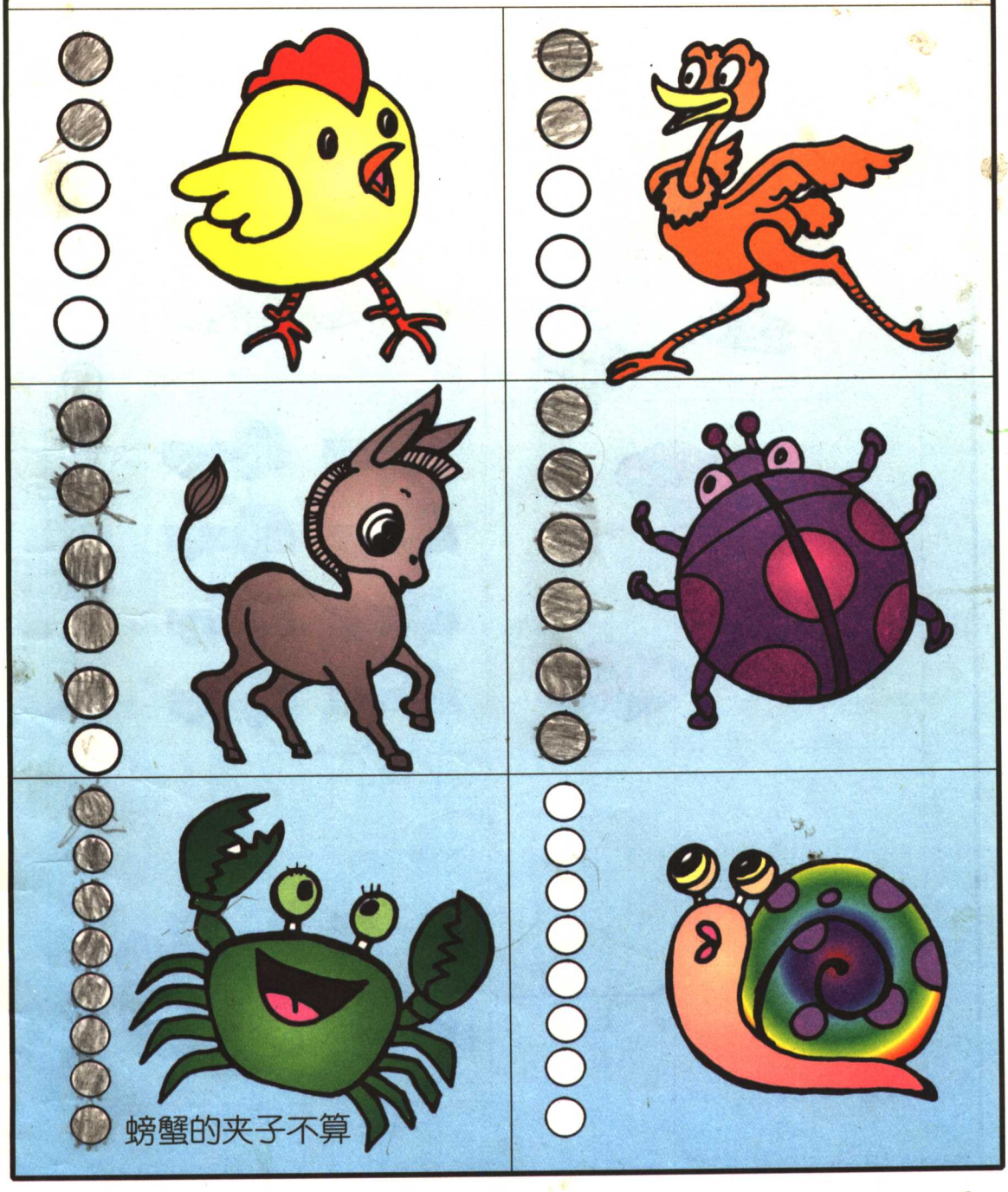

下图中的动物各有几条腿？有几条腿就给图旁的几个○涂色，没有腿的不涂色。

数一数

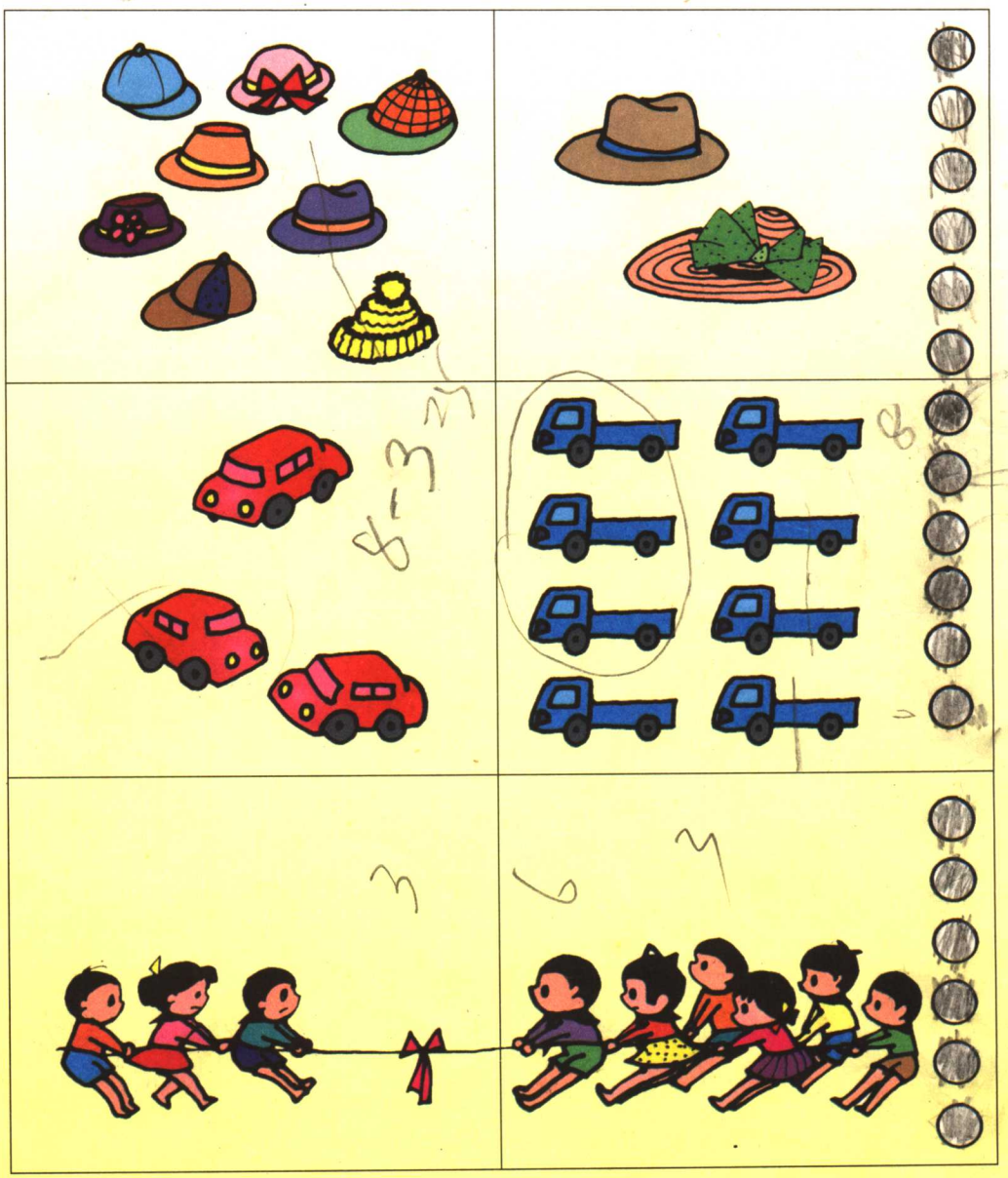

下图中左右两边的帽子、汽车和小朋友哪边多？多几个？多几个就给几个○涂色。

算一算

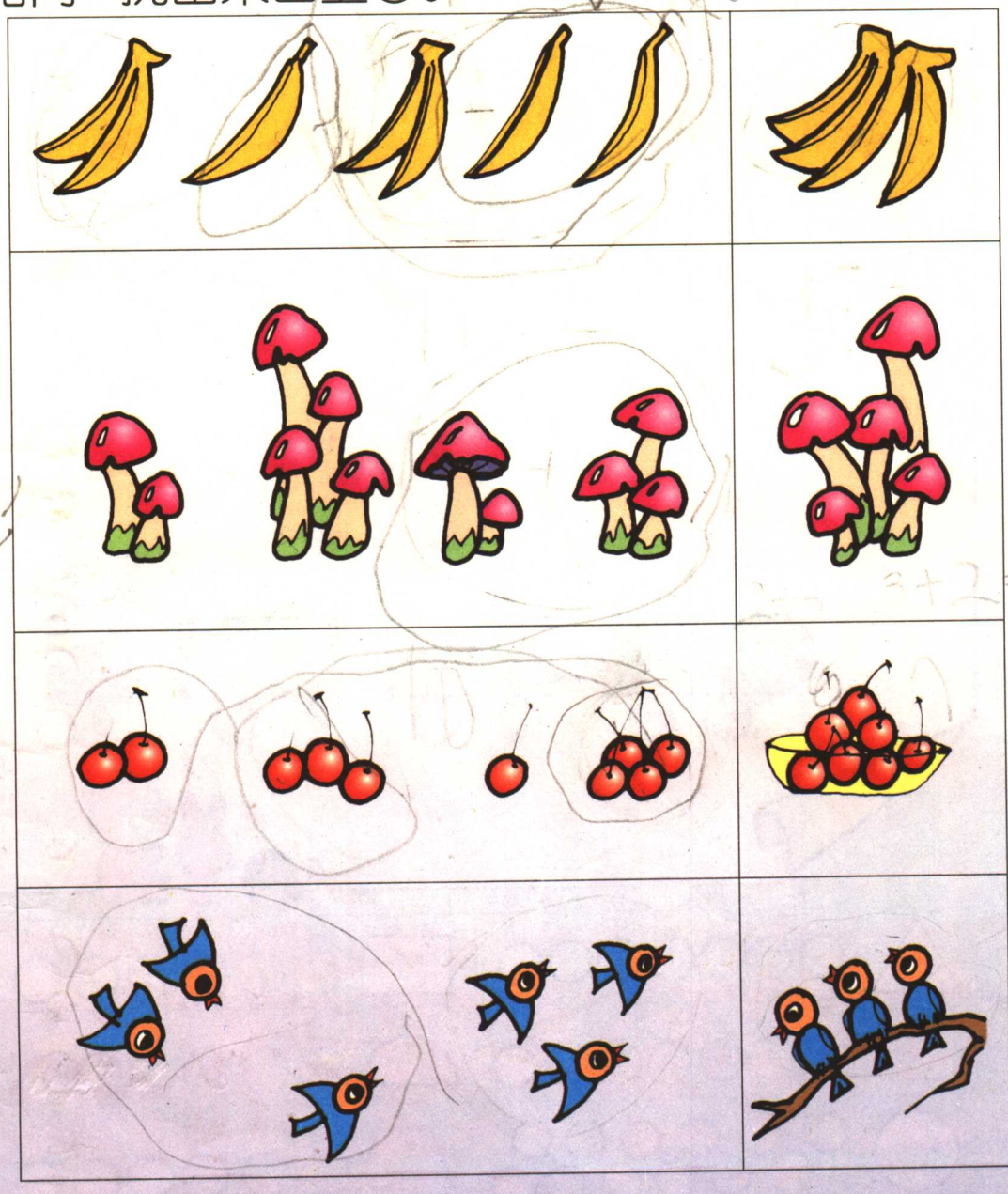

左图哪两组的香蕉、蘑菇、沙果、小鸟加起来的数与右边的香蕉、蘑菇、沙果、小鸟数相同？挑出来画上◎。

数一数

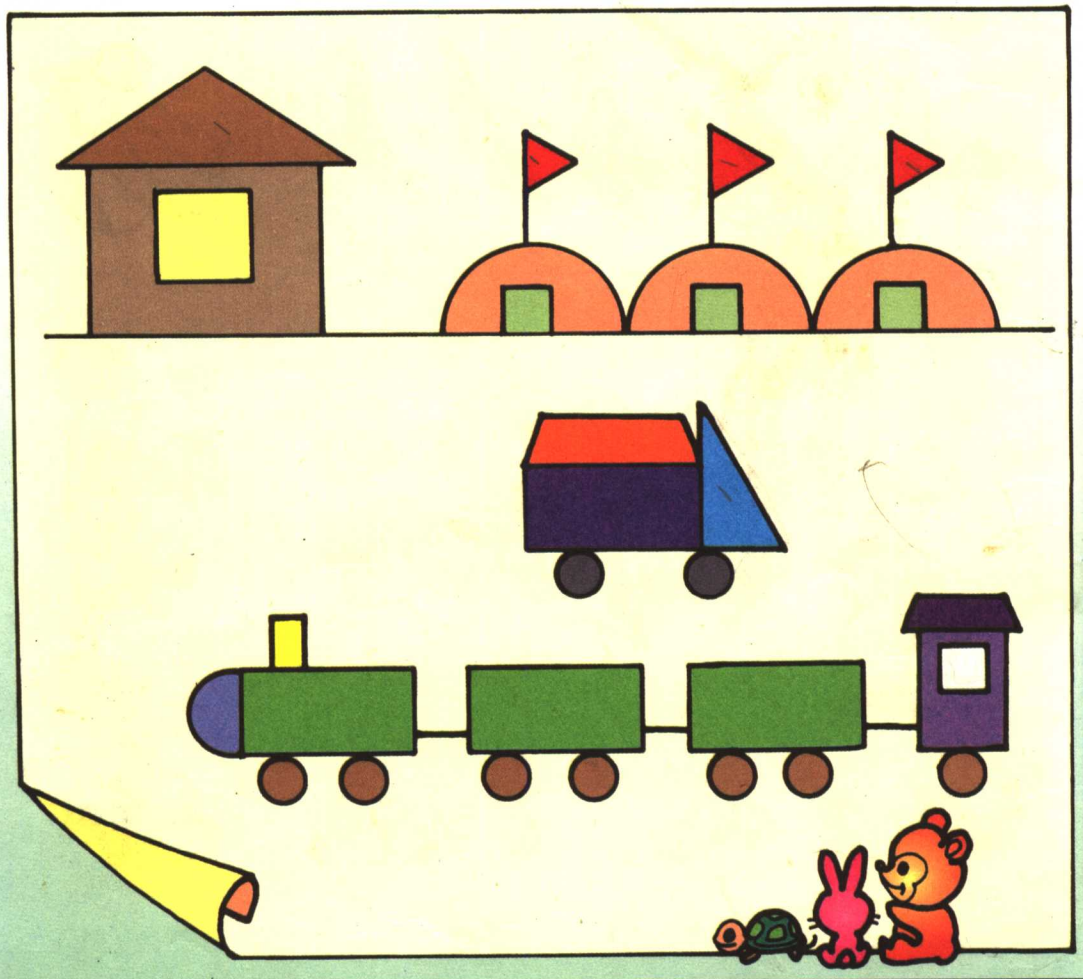

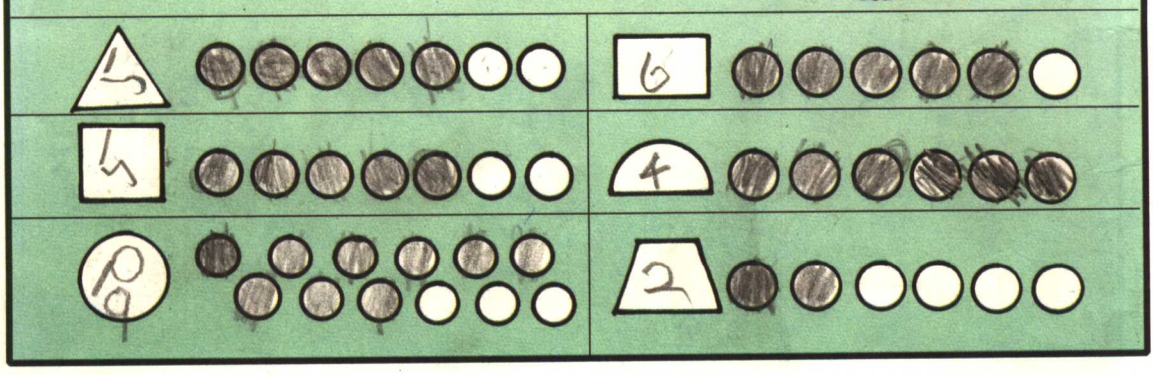

下图中各有多少个△、□、○、▭、◠、⏢形？有几个就给几个○涂色。

算一算

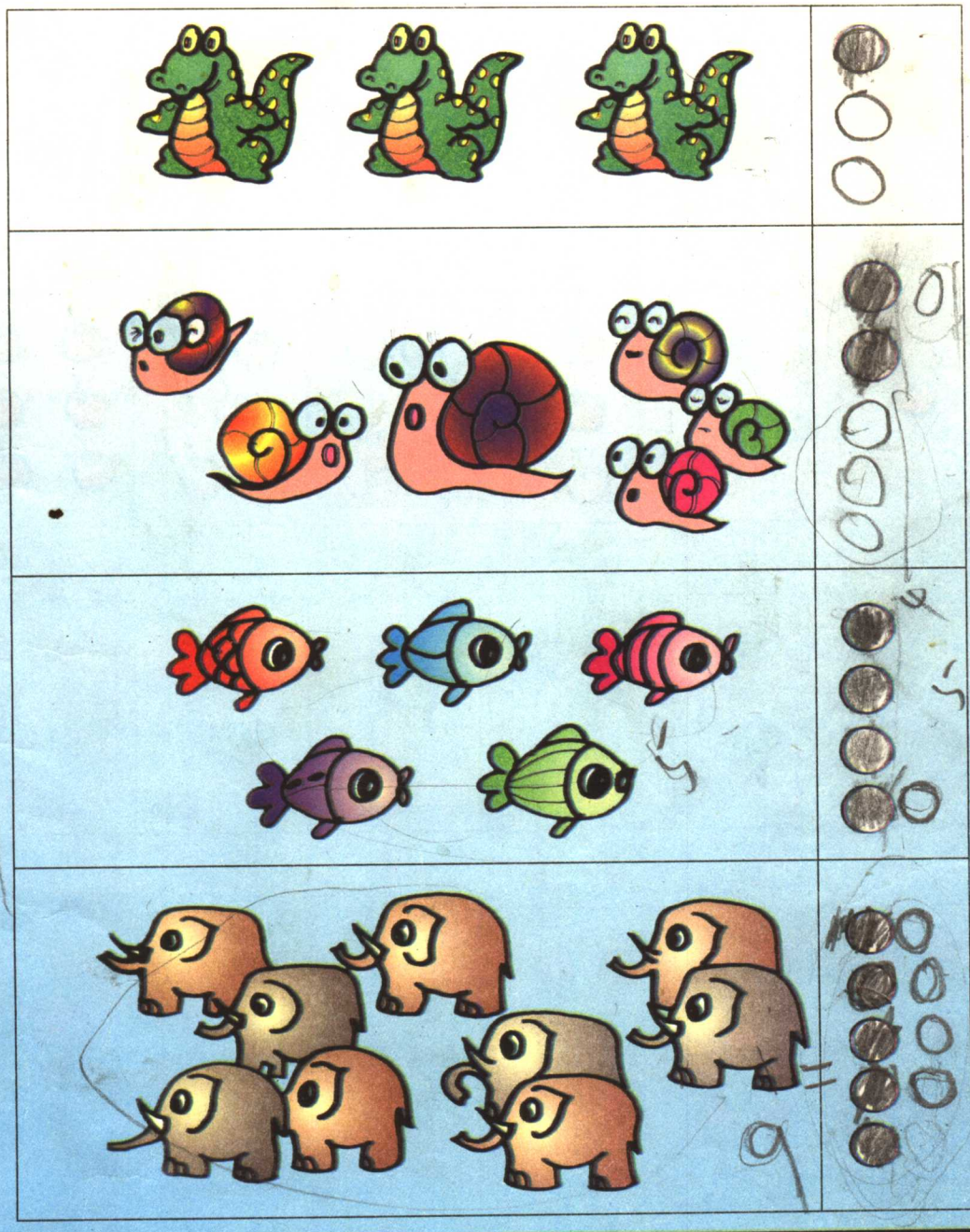

要使右边的○和左边的动物数一样多，还要增加几个○？增加几个就画几个○。

填空

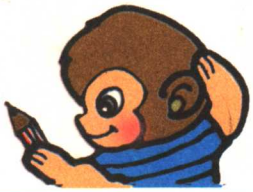

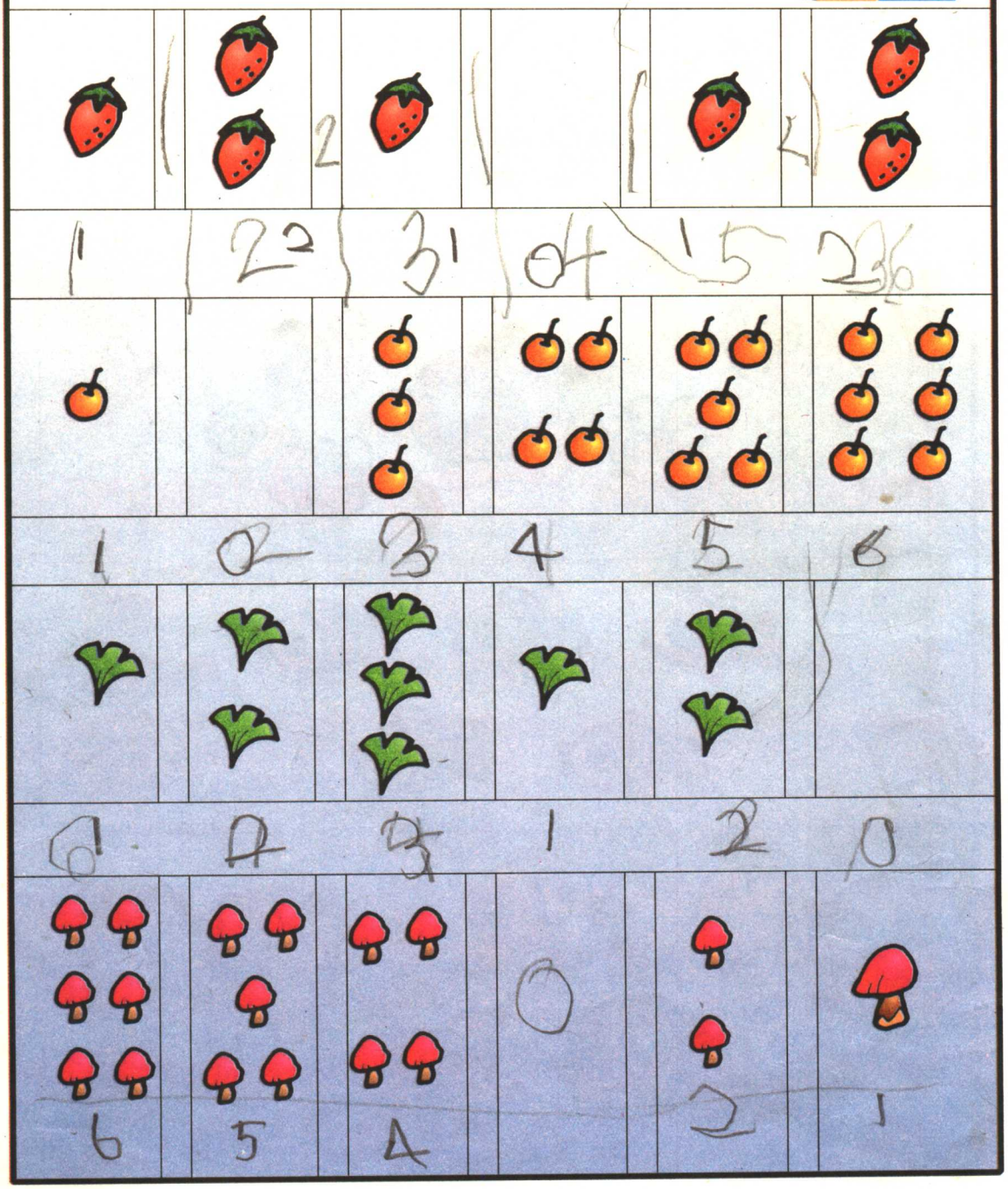

在下面的各个空格里应当填入什么才合理？填几个？请用笔画上。

试读结束：需要全本请在线购买： www.ertongbook.com